BHADRAK ENGINEERING SCHOOL & TECHNOLOGY (BEST),

ASURALI, BHADRAK

Fluid Mechanics

(Th- 03)

(As per the 2019-20 syllabus of the SCTE&VT, Bhubaneswar, Odisha)

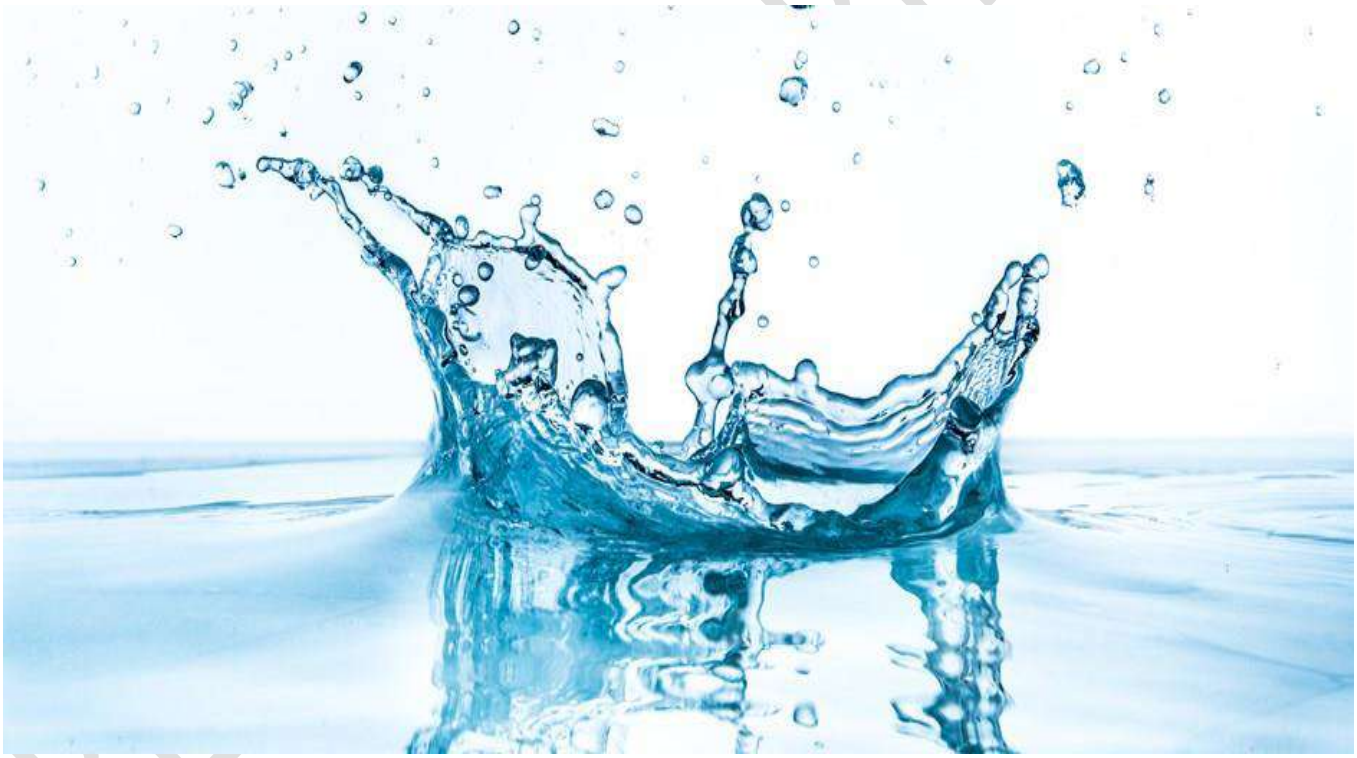

Fourth Semester

Mechanical Engg.

Prepared By: *Er L Mohapatra*

FLUID MECHANICS (TH- 03)

CHAPTER-WISE DISTRIBUTION OF MARKS

CHAPTER	TOPICS	PERIOD AS PER SYLLABUS	EXPECTED MARKS
01	PROPERTIES OF FLUID	08	15
02	FLUID PRESSURE AND ITS MEASUREMENT	08	15
03	HYDROSTATICS	08	12
04	KINEMATICS OF FLOW	08	18
05	ORIFICE, NOTCHES& WEIR	08	10
06	FLOW THROUGH PIPE	10	15
07	IMPACT OF JET	10	15
TOTAL		**60**	**100**

BEST, Asurali, Bhadrak

CHAPTER NO.- 01

PROPERTIES OF FLUID

LEARNING OBJECTIVE:

1.1 Define fluid

1.2 Description of fluid properties like Density, Specific weight, specific gravity, specific volume and solve simple problems.

1.3 Definitions and Units of Dynamic viscosity, kinematic viscosity, surface tension Capillary phenomenon

1.1 INTRODUCTION

Fluid mechanics is the branch of engineering science which deals with the study of fluids and its properties and forces which cause motion of different layer.

FLUID:

Fluid is a substance as a liquid or gas i.e., capable of flowing and yields easily through small external pressure.

Ex- water, air, petrol, etc

1.2 PROPERTIES OF FLUID:

1) Density or Mass Density:

- Density or mass density of a fluid is defined as the ratio of mass of a fluid to its volume. Thus, mass per unit volume of a fluid is called density.
- It is denoted by ρ.

  Mathematically:
- $Mass\ Density, \rho = \frac{\text{mass of fluid}}{\text{volume of fluid}}$
- Units – gm/cm^3, kg/m^3, gm/cc
- The value of density of 1000 kg/m^3 or 1 gm/cm^3
- Density of water is maximum at 4˚C

2) Specific Weight or Weight density:

- Specific weight or weight density of a fluid of a fluid is defined as the ratio between weight of the fluid to its volume.
- It is denoted by w.
- Mathematically,
- $Specific\ Weight,\ \omega = \frac{\text{weight of fluid}}{\text{volume of fluid}} = \frac{\text{mass of fluid x acceleration due to gravity}}{\text{volume of fluid}} = \rho \times g$
- Units- N/m^3, kgf/m^3, dyne/cm^3
- Weight density of water is 9810 N/m^3

3) Specific gravity:

- It is defined as the ratio between density or weight density of a fluid to the density or weight density of a standard fluid.
- It is also known as relative density.

BEST, Asurali, Bhadrak

- It is denoted by S.
- Mathematically,

$$Specific\ gravity = \frac{\text{density or weight density of fluid}}{\text{density or weight density of standard fluid}}$$

- For gas standard fluid is air, for liquid standard fluid is water.

4) **Specific Volume:**

- Specific volume of a fluid is defined as the volume occupied by a unit mass or volume per unit mass of a fluid is called specific volume.
- Specific volume = $\frac{\text{volume of fluid}}{\text{mass of fluid}}$

$$= \frac{1}{\frac{\text{mass of fluid}}{\text{volume of fluid}}}$$

$$= 1/\rho$$

- It is reciprocal of density. It is expressed in m^3/kg.

PROBLEM-01

Calculate the specific gravity, density and weight density of one litre of a liquid which weighs 7N.

Data given

Volume= 1 litre =0.001 m^3

Weight= 7 N

To be found

Specific gravity(S) =?

Density (ρ)=?

Weight density(w) =?

Calculation

1. Specific Weight (w) = $\frac{\text{weight of fluid}}{\text{volume of fluid}} = \frac{7}{0.001}$ = =7000 N/m^3

2.Density (ρ)= $\frac{\text{weight density}}{\text{acceleration due gravity}}$

$$= \frac{7000}{9.81} = 713.5\ kg/m^3$$

3.Specific gravity (S) = $\frac{\text{density of liquid}}{\text{density of water}}$

$$= \frac{713.5}{1000} = 0.713 \text{ (Ans)}$$

PROBLEM-02

Calculate the density, specific weight and weight of one litre of petrol of specific gravity=0.7.

BEST, Asurali, Bhadrak

Data given

Specific gravity(s)= 0.7

Volume= 1 litre= 0.001 m^3

To be found

Density (ρ)=?

Specific Weight (w)=?

Weight (w)=?

Calculation

We know specific gravity= density of liquid/ density of standard fluid

Hence density of liquid= sp. Gravity × density of standard fluid

$= 0.7 \times 1000 = 700\ kg/m^3$

Specific weight(w)= density × acceleration due to gravity

$= 700 \times 9.81 = 6867\ N/m^3$

We know weight density= weight/volume

∴weight= weight density× volume

$= 6867 \times 0.001 = 6.867\ N$

1.3 Viscosity:

- Viscosity is defined as the property of a fluid which offers resistance to the movement of one layer over another adjacent layer.
- When two layer of a fluid a distance dy apart move one another at different velocities, say u and u+du as shown in fig. below, the viscosity together with relative velocity causes a shear stress acting between the fluid layers.
- The top layer causes a shear stress on the adjacent bottom layer and the bottom layer causes a shear stress on adjacent top layer; this shear stress is directly proportional to the rate of change of velocity with respect to y.
- Mathematically,

$$\tau\ \alpha\ \left(\frac{du}{dy}\right)$$

$$\text{or,} \qquad \tau = \mu\ \left(\frac{du}{dy}\right)$$

Where, μ = constant of proportionality is known as coefficient of viscosity or dynamic viscosity.

$\frac{du}{dy}$ = velocity gradient or rate of change of velocity

$$\mu = \frac{\tau}{\left(\frac{du}{dy}\right)}$$

Units- Ns/m^2, Dyne s/ cm^2, Kgf-s/ m^2

One Dyne s/ cm^2 is called one ***poise***.

BEST, Asurali, Bhadrak

1.3 Kinematic Viscosity:

It is the ratio between dynamic viscosity to the density of the fluid. It is denoted by ν.

Mathematically,

$$Kinematic\ Viscosity, \nu = \frac{Dynamic\ Viscosity, \mu}{Fluid\ mass\ density, \rho}$$

Units: m^2/s, cm^2/s

1 cm^2/s = 1 ***stoke***

1.3 Surface Tension

- It is defined as a tensile force acting on the surface of a liquid in contact with a gas or om the surface between two immiscible liquids such that the contact surface behaves like a stretched membrane.
- It is the property of a fluid by virtue of which its free surface behaves like a stretched membrane and supports comparatively heavier object placed over it.
- Units: N/m
- Surface tension of liquid droplet, P=4σ/d
- Surface tension of a hollow bubble, P=8σ/d
- Surface tension of a liquid jet, P=2σ/d

1.

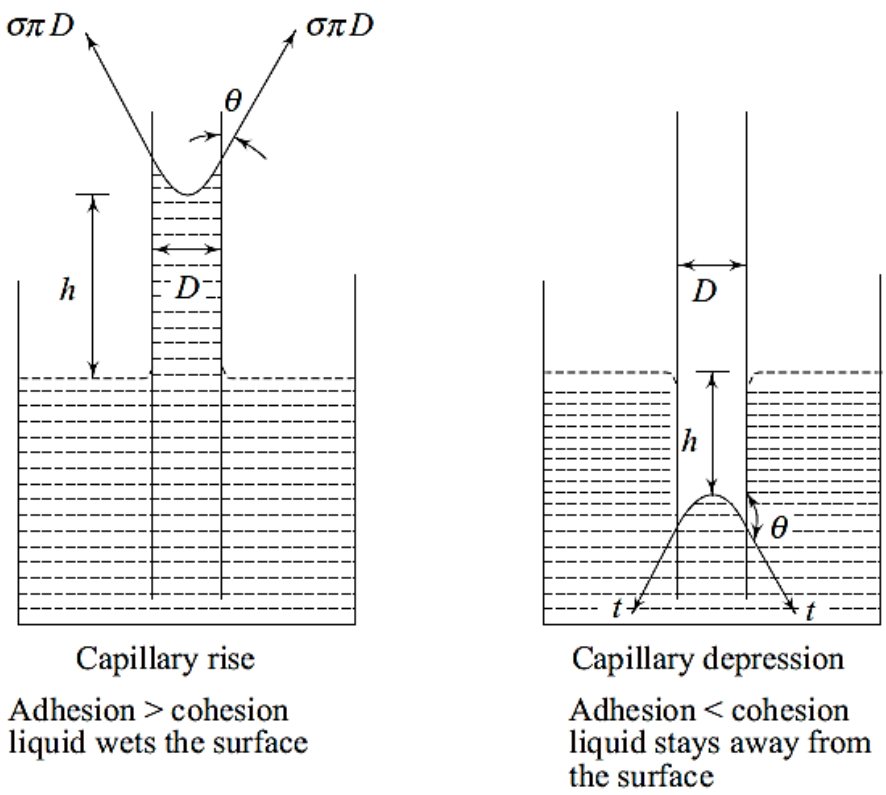

3 Capillarity

- it is defined as a phenomenon of rise or fall of a liquid surface in a small tube relative to the adjacent general level of liquid when the tube is held vertically.
- The rise in liquid level is called capillary rise, and the fall of liquid level is called capillary fall.
- Capillary rise, Δh= 4σcosθ/d ρ g
  Θ=0˚ in case of water
- Capillary fall, Δh= 4σcosθ/d ρ g
  Θ=128˚ in case of mercury
- Capillary rise occurs in case of water and capillary fall occur in case of mercury.

TYPES OF FLUID

(1) Ideal fluid:

The fluid which is incompressible and no viscosity is called ideal fluid. It is an imaginary fluid as all existing fluids have some viscosity.

(2) Real fluid:

A fluid that possesses viscosity is called real fluid. In actual practice all the fluids are real fluid.

(3) Newtonian fluid:

The fluid which obeys newtons law of viscosity is called Newtonian fluid.

(4) Non-Newtonian fluid:

The fluid which does not obey the newtons law of viscosity is called non-Newtonian fluid.

(5) Ideal plastic fluid:

A fluid in which shear stress is more than yield value and the shear stress is directly proportional to the rate of shear strain is called ideal plastic fluid.

POSSIBLE SHORT TYPE QUESTIONS WITH ANSWER

1. **Define mass density and specific gravity? (S-2019, 2022)**

- Ans- **Density or mass density** of a fluid is defined as the ratio of mass of a fluid to its volume. Thus, mass per unit volume of a fluid is called density.
- It is denoted by ρ.

Mathematically:

- Mass density (ρ)= mass of fluid/volume of fluid
- Units – gm/cm^3, kg/m^3, gm/cc

Specific gravity

- It is defined as the ratio between density or weight density of a fluid to the density or weight density of a standard fluid.
- It is also known as relative density.
- It is denoted by S.
- Mathematically,

$$\text{specific gravity} = \frac{\text{density or weight density of fluid}}{\text{density or weight density of standard fluid}}$$

2. **Define specific weight and specific volume? (S-2019, S-2024)**

- Ans- Specific weight or weight density of a fluid of a fluid is defined as the ratio between weight of the fluid to its volume.
- It is denoted by w.
- Mathematically,

BEST, Asurali, Bhadrak

- Specific Weight = $\frac{\text{weight of fluid}}{\text{volume of fluid}}$
- $= \frac{\text{mass of fluid x acceleration due to gravity}}{\text{volume of fluid}}$

$$w = \rho \times g$$

- Units- N/m^3, kgf/m^3, $dyne/cm^3$
- Weight density of water is 9810 N/m^3
- **Specific volume** of a fluid is defined as the volume occupied by a unit mass or volume per unit mass of a fluid is called specific volume.
- Specific volume = $\frac{\text{volume of fluid}}{\text{mass of fluid}}$

$$= \frac{1}{\frac{\text{mass of fluid}}{\text{volume of fluid}}}$$

$$= 1/\rho$$

- It is reciprocal of density. It is expressed in m^3/kg.

3. Define specific gravity and state its units? (S-2019, S-2024)

- It is defined as the ratio between density or weight density of a fluid to the density or weight density of a standard fluid.
- It is also known as relative density.
- It is denoted by S.
- Mathematically,

$$\text{specific gravity} = \frac{\text{density or weight density of fluid}}{\text{density or weight density of standard fluid}}$$

- For gas standard fluid is air, for liquid standard fluid is water.

4. What is kinematic viscosity and states its units? (2019-S)

Ans- It is the ratio between dynamic viscosity to the density of the fluid. It is denoted by ν.

Mathematically,

$$\text{Kinematic viscosity} = \frac{\text{Dynamic viscosity}}{\text{Fluid mass density}}$$

$$\nu = \frac{\mu}{\rho}$$

units: - m^2/s, cm^2/s

$1\ cm^2/s = 1$ stoke

5. **Define Fluid with examples. (S-2024)**

Ans: Fluid is a substance as a liquid or gas i.e., capable of flowing and yields easily through small external pressure.

Example- water, air, petrol, etc

6. Define Capillarity. (S-2023,2024)

- Ans: It is defined as a phenomenon of rise or fall of a liquid surface in a small tube relative to the adjacent general level of liquid when the tube is held vertically.
- The rise in liquid level is called capillary rise, and the fall of liquid level is called capillary fall.

BEST, Asurali, Bhadrak

POSSIBLE LONG TYPE QUESTIONS

1. A volume of $5m^3$ of certain fluid weight 20KN. Determine specific gravity, mass density and specific weight of the liquid? (2018-S)

BEST, Asurali, Bhadrak

CHAPTER NO.-02

FLUID PRESSURE AND ITS MEASUREMENT

LEARNING OBJECTIVE

2.1 Definitions and units of fluid pressure, pressure intensity and pressure head.

2.2 Statement of Pascal's Law.

2.3 Concept of atmospheric pressure, gauge pressure, vacuum pressure and absolute pressure

2.4 Pressure measuring instruments Manometers (Simple and Differential)

2.4.1 Bourdon tube pressure gauge (Simple Numerical)

2.5 Solve simple problems on Manometer.

2.1 INTRODUCTION

- When a fluid contained in a vessel it exerts force on each side and bottom of the vessel. This force per unit area of a fluid is called fluid pressure or simply pressure.
- Thus, force per unit area of a fluid is called fluid pressure.
- Instrument used for measurement of pressure is barometer.
- Units-N/M^2, N/CM^2, Dyne/ CM^2, Pascal, KPa, etc
- Its bigger unit is bar

  I bar $=10^5 N/M^2$ or 10^5 Pascal

  Pressure at a point of height h from free surface of liquid –

  $P = \rho gh$

  $h= P/\rho g$, where $P/\rho g$ is called pressure head

2.2 PASCAL'S LAW:

It states that the pressure or intensity of pressure at a point in a static fluid is equal in all direction.

$P_X = P_Y = P_Z$

Where P_X= pressure fluid in X direction

P_Y = pressure fluid in Y direction

P_z = pressure fluid in Z direction

2.3 ATMOSPHERIC PRESSURE, ABSOLUTE, GAUGE AND VACUUM PRESSURE

- Usually, pressure on a fluid is expressed in two different ways by assuming two different datums in two different systems.
- In one system, the absolute zero or complete vacuum is adopted as the datum where as in other system, the pressure above the atmospheric pressure is considered.

BEST, Asurali, Bhadrak

Atmospheric pressure (P_{atm})

The pressure exerted by the envelope of air surrounding the earth's surface is known as atmospheric pressure.

$P_{atm} = W_{hg}\, h$

Where $W_{hg}\, h$ = weight density or specific weight of fluid

h= height of the fluid in barometric tube.

Absolute Pressure (P_{ab})

The pressure which is measured with reference to absolute vacuum pressure or zero pressure is called absolute pressure.

Gauge Pressure (P_{ga})

- The pressure which is measured by taking the atmospheric pressure as datum is called gauge pressure.
- This is the pressure which is measured by a pressure measuring instrument.
- The atmospheric pressure is taken as zero.

Vacuum Pressure (P_{vac})

- The pressure which is below the atmospheric pressure is called vacuum pressure.
- It is also called suction pressure or negative gauge pressure.

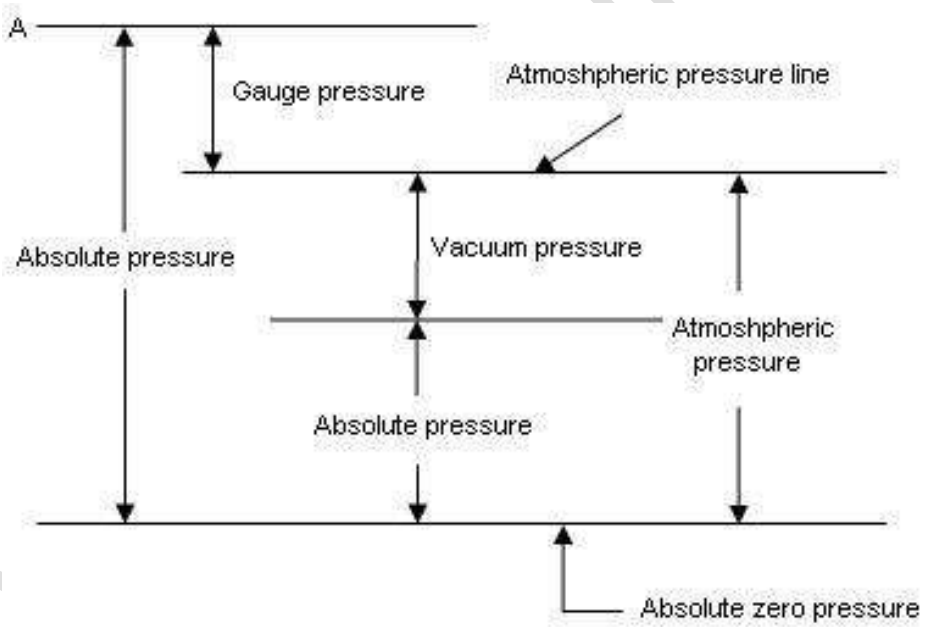

Absolute pressure = Atmospheric Pressure + Gauge Pressure

$P_{abs} = P_{atm} + P_{gauge}$

$P_{abs} = P_{atm} - P_{vacuum}$

<u>Problem-1</u>

The reading of a barometer is found to be 760 mm of Hg. What should be the atmospheric pressure in N/M^2 and in terms of water if sp. Gravity of Hg is 13.6?

Data given

h_1= 760 mm of Hg

$s_1 = 13.6$

we know density (ρ_1) = 13600 kg/m^3

we know atmospheric pressure

$P_{atm} = \rho_1 g h_1 = 13600 \times 9.81 \times 0.760 = 101435.4$ N/m^2

Let h_2 be the atmospheric pressure in terms of head of water

We know the relationship $s_1 h_1 = s_2 h_2$

$13.6 \times 760 = 1 \times h_2$

$h_2 = 10.34$ m of water

PROBLEM-02

A hydraulic press has a ram of 30cm diameter and a plunger of 4.5 cm diameter. Find the weight lifted by the hydraulic press when the force applied at the plunger is 500N.

Solution

Dia. of ram D= 30 cm= 0.3m

Dia. of plunger d= 4.5cm=0.045m

Force on plunger, F=500N

Area of ram (A)= $\pi/4\ D^2 = \pi/4 \times 0.3^2 = 0.07068$m^2

Area of plunger(a) = $\pi/4 d^2 = \pi/4 \times 0.045^2 = 0.00159$ m^2

Pressure intensity due to plunger = $\frac{\text{force on the plunger}}{\text{area of Plunger}}$

$$\frac{F}{A} = \frac{500}{0.00159} = 314465.4 \text{ N/m}^2$$

Due to pascal's law the intensity of pressure will be equally transmitted in all direction.

Hence the pressure intensity at the ram= 314465.4 N/m^2

But pressure intensity at ram = $\frac{\text{Weight}}{\text{area of ram}}$

$$\frac{W}{A} = \frac{W}{0.07068} \text{N/m}^2$$

Weight = $314465.4 \times 0.07068 = 22222$ N = 22.222 KN. ans

2.4 PRESSURE MEASURING INSTRUMENT:

The pressure of fluid is measured by the following devices-

(1) Manometer
(2) Mechanical gauge

MANOMETER

Manometers are defined as the devices used for measuring the pressure in a fluid by balancing the column of fluid by the same or another column of the fluid. They are classified as: -

(a) Simple manometer
(b) Differential manometer

Mechanical gauge

Mechanical gauge is defined as the devices as the devices used for measuring the pressure by balancing the fluid column by the spring weight or dead weight. The most commonly used mechanical gauges are-

BEST, Asurali, Bhadrak

(1) Diaphragm pressure gauge
(2) Bourdon tube pressure gauge
(3) Dead weight pressure gauge
(4) Bellows pressure gauge

SIMPLE MANOMETER

- A simple manometer consists of a glass tube having one end is connected to the point where pressure is to be measured and another end is opened to the atmosphere.
- Common type of simple manometers is
  (1) Piezometer
  (2) U-tube manometer
  (3) Single column manometer

PIEZOMETER

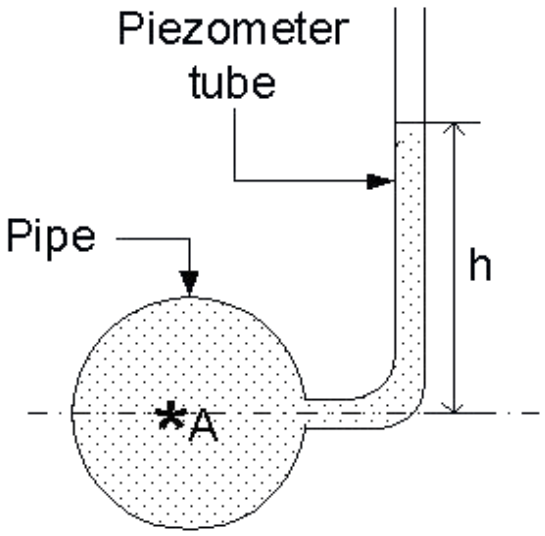

It is the simplest form of manometer used for measuring gauge pressure. one end of this manometer is connected where pressure is to be measured and another end is opened to the atmosphere.

Pressure at A (P_A)= ρ g h N/m^2

U-TUBE MANOMETER

- It consists of a glass tube bent in U-shape, one end of which is connected to a point at where pressure is to be measured and another end remains opens to the atmosphere.
- The tube generally contains mercury or any other liquid whose specific gravity is greater than the specific gravity of the liquid whose pressure is to be measured.

For gauge pressure

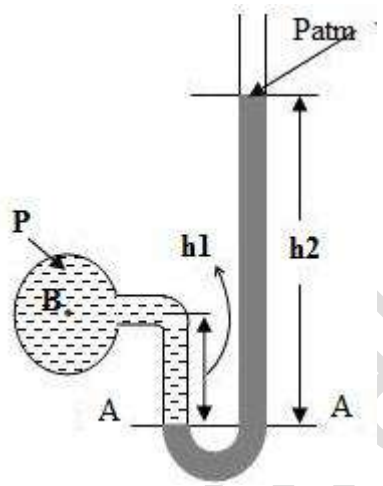

Let B is the point at which pressure is to be measured, whose value is P. the datum line is A-A
Let h_1 = height of the liquid above datum line
h_2= height of the heavy liquid above datum line

S_1 = sp. gr. Of light liquid

S_2 = sp. gr. Of heavy liquid

ρ_1 = density of light liquid = $S_1 \times 1000$

ρ_1 = density of heavy liquid = $S_2 \times 1000$

Pressure above datum in left limb = $P + \rho_1 g h_1$

Pressure above datum in right limb = $\rho_2 g h_2$

Equating the two pressures, $P + \rho_1 g h_1 = \rho_2 g h_2$

$$P = \rho_2 g h_2 - \rho_1 g h$$

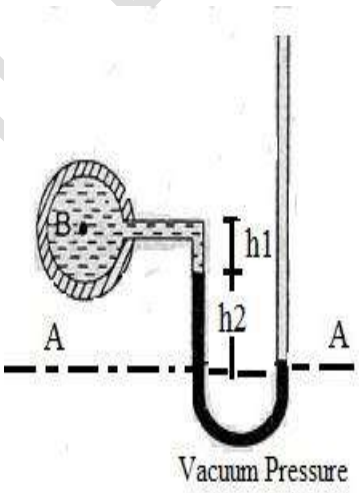

<u>For vacuum pressure</u>

Pressure above datum in left limb = $P + \rho_1 g h_1 + \rho_2 g h_2$

Pressure above datum in right limb = 0

Equating the two pressures, $P + \rho_1 g h_1 + \rho_2 g h_2 = 0$

$$P = -(\rho_1 g h_1 + \rho_2 g h_2)$$

Pressure above datum in left limb = $P + \rho_1 g h_1 + \rho_2 g h_2$

Pressure above datum in right limb = 0

Equating the two pressures, $P + \rho_1 g h_1 + \rho_2 g h_2 = 0$

$$P = -(\rho_1 g h_1 + \rho_2 g h_2)$$

DIFFERENTIAL MANOMETER

- Differential manometers are defined as the devices used for measuring the difference of pressure between two points in a pipe or in two different pipes.
- A differential manometer consists of a u-tube, containing a heavy liquid, whose two ends are connected to the points, whose pressure is to be measured.
- Most commonly types of differential manometers are-
  (1) U-tube Differential manometer
  (2) Inverted Differential manometer

<u>U-TUBE DIFFERENTIAL MANOMETER</u>

BEST, Asurali Bhadauk

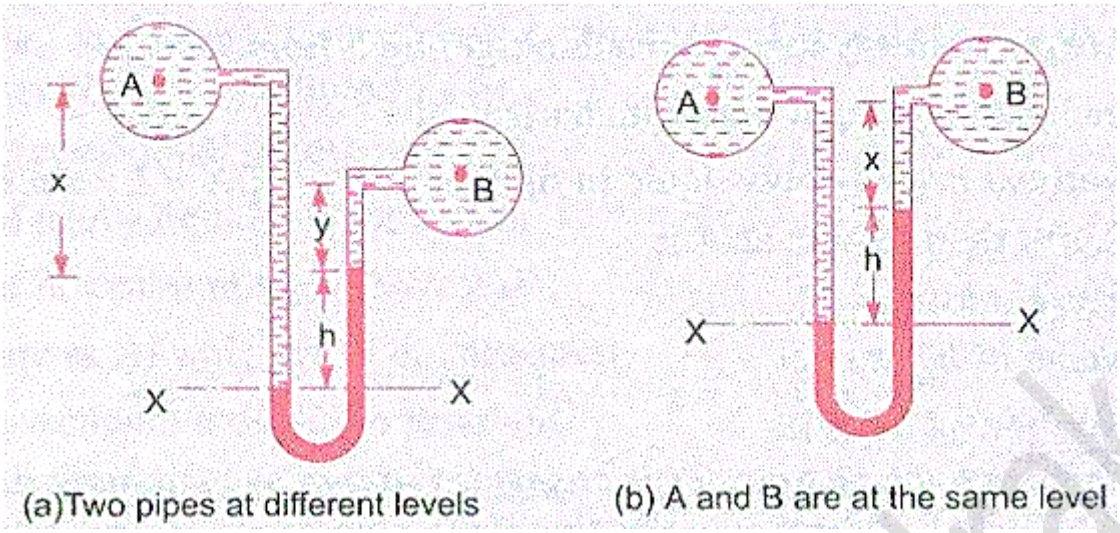

(a) Let the two points A and B are at different level and also contains liquids of different sp.gr. these two points are connected to the differential manometer. Let the pressure at A and B are P_A and P_B.

$P_A - P_B = h \times g\,(\rho_g - \rho_1) + \rho_2\, g\, y - \rho_1\, g\, x$

(b) Let the two points A and B are at same level and also contains differential manometer. Let the pressure at A and B are P_A and P_B.

$P_A - P_B = h \times g\,(\rho_g - \rho_1)$

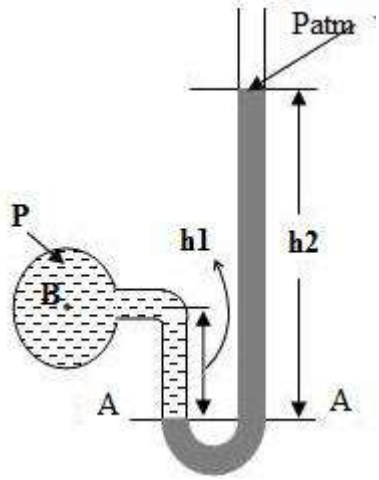

PROBLEM NO -03

The right limb of a simple u-tube manometer containing mercury is open to the atmosphere while the left limb is connected to a pipe in which a fluid of sp. gr. 0.9 is flowing. The centre of the pipe is 12 cm below the mercury in the right limb. Find the pressure of fluid in the pipe if the difference of mercury level in the two limbs is 20cm.

Solution

Sp.gr. of fluid, S_1= 0.9

Density of fluid (ρ_1) = 900kg/m^3

Sp.gr. of mercury, S_2= 13.6

Density of mercury(ρ_2) = 13600kg/m^3

Difference of mercury level h_2= 20cm=0.2 m

Height of fluid from A-A, h_1= 20-12=8 cm = 0.08m

We know that pressure of fluid in pipe P = $\rho_2\, g\, h_2 - \rho_1 g\, h_1$

$= 13600 \times 9.81 \times 0.2 - 1000 \times 9.81 \times 0.08$

$= 26683 - 706 = 25977$ N/m^2 = 2.5977 N/cm^2(ans)

2.4.1 BOURDON TUBE PRESSURE GAUGE

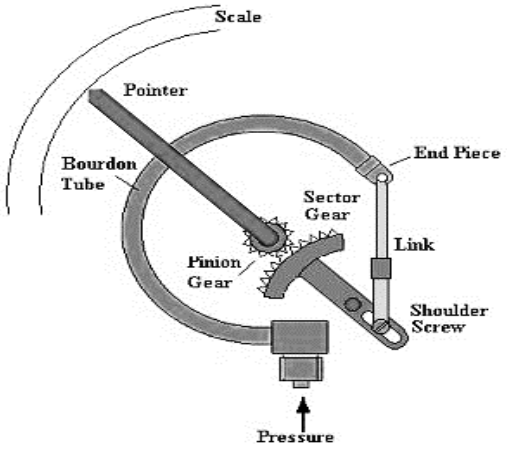

The most common type of pressure gauge is a bourdon's tube pressure gauge. It is the simple in construction and is generally used for measuring high pressure. A bourdon gauge uses a coiled tube, which as it expands due to pressure increase causes a rotation of an arm connected to the tube. It consists of a hollow coiled metallic tube usually made of bronze or nickel as shown in fig. one end of the tube is sealed and other end is connected to the pipe whose pressure is to be measured. When the pressure in the hollow tube increases, the tube will tend to uncoil and when the pressure decreases it will tend to coil more tightly. This movement is

BEST, Asuali, Bhadrak

transferred through a rack and pinion arrangement connected to a pointer over a calibrated dial, directly giving the pressure of fluid. This gauge is capable of measuring both positive and negative gauge pressure.

POSSIBLE SHORT TYPE QUESTION WITH ANSWERS

1. Define manometer & classify it. (S-2024)

Ans: Manometers are defined as the devices used for measuring the pressure in a fluid by balancing the column of fluid by the same or another column of the fluid. They are classified as: -

(i) Simple manometer

(ii) Differential manometer

2. Define piezometer?

Ans- It is the simplest form of manometer used for measuring gauge pressure. one end of this manometer is connected where pressure is to be measured and another end is opened to the atmosphere.

3. What is the use of differential manometer?

Ans- differential monometer are used where difference of pressure is to be measured.

4. State Pascal's Law. (S-2022, 2023, 2024)

Ans: It states that the pressure or intensity of pressure at a point in a static fluid is equal in all direction.

$P_X = P_Y = P_Z$

Where P_X= pressure fluid in X direction

P_Y = pressure fluid in Y direction

P_z = pressure fluid in Z direction

5. Write down the relationship between Atmospheric pressure, Gauge pressure & Absolute pressure. (S-2022)

Ans: Absolute pressure = Atmospheric Pressure + Gauge Pressure

$P_{abs} = P_{atm} + P_{gauge}$

$P_{abs} = P_{atm} - P_{vacuum}$

BEST Asurali, Bhadrak

POSSIBLE LONG TYPE QUESTIONS

Q.1) Explain the working of bourdon tube pressure gauge. (2018-S)

Q.2) Explain absolute pressure, gauge pressure, vacuum pressure and their relationship through a plot. (2019-S)

Q.3) calculate the pressure due to a column of 0.5m of

(i) water

(ii) oil of specific gravity of 0.82

(iii) mercury.

Assume the density of water = 1000kg/m^3 (2019-S)

Q.4) a simple U-tube manometer containing mercury, the left limb is connected to a pipe in which a fluid of sp. gravity 0.8 is flowing. The centre of the pipe is 6cm below the level of mercury in right limb. Find the pressure of fluid in pipe of difference of mercury level in two limbs is 18cm. (2019-S)

BEST, Asurali, Bhadrak

CHAPTER NO. -03

HYDROSTATICS

LEARNING OBJECTIVE

3.1 Definition of hydrostatic pressure

3.2 Total pressure and centre of pressure on immersed bodies (Horizontal and Vertical Bodies)

3.3 Solve Simple problems.

3.4 Archimedes 'principle, concept of buoyancy, meta centre and meta centric height (Definition only)

3.5 Concept of floatation

3.1 HYDROSTATIC PRESSURE

- Hydrostatics is the branch of fluid mechanics which deals with the study of fluid at rest.
- This means that there will be no relative motion between the adjacent or neighbouring fluid layers.
- There is no shear stress acting on the fluid.
- Then the forces acting on the fluid particle will be –
  1. Due to pressure of fluid normal to the surface

  2.Due to gravity.

3.2 TOTAL PRESSURE AND CENTRE OF PRESURE

Total pressure is defined as the force exerted by a static fluid on a surface either plane or curved when the fluid comes in contact with the surfaces. This force always acts normal to the surface.

- Centre of pressure is defined as the point of application of total pressure on the surface.
- There are four cases of submerged surface on which the total pressure force and centre of pressure is to be determined. The submerged surfaces may be:
  (1) Vertical plane surface
  (2) Horizontal plane surface
  (3) Inclined plane surface
  (4) Curved plane surface

VERTICAL PLANE SURFACE SUBMERGED IN LIQUID

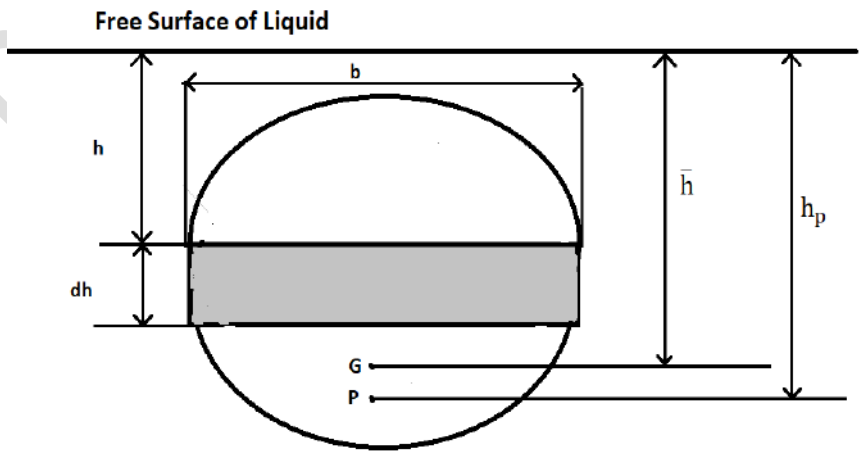

Consider a plane vertical surface of arbitrary shape immersed in a liquid as shown in fig.

RESTI, Asurali, Bhadrak

Let A = total area of the surface

$\bar{h}$= distance of C.G of the area from the free surface of liquid

G = centre of gravity of plane surface

P = centre of pressure

$h^x = h_p$ = distance of centre of the pressure from the free surface of liquid.

total pressure (F) = $\rho g A \bar{h}$

centre of pressure, $h^x = (I_G/A\,\bar{h}) + \bar{h}$

3.1 PROBLEM

A rectangular plane surface is 2 m wide and 3 m deep. It lies in vertical plane in water. Determine the total pressure and position of centre of pressure on the plane surface when its upper edge is horizonal and (a) coincides with water surface (b) 2.5 m below the free surface.

Solution

Width of plane surface, b = 2m

Depth of plane surface, d= 3m

(a) Upper edge coincides with water surface

Total pressure force (F) = $\rho g A \bar{h}$

$= 1000 \times 9.81 \times (3 \times 2) \times (3/2)$

= 88290 N (Ans)

Centre of pressure

$I_G = bd^3/12 = 2 \times 3^3/12 = 4.5\ m^4$

$h^x = (I_G/A\,\bar{h}) + \bar{h}$

$= 4.5/(6 \times 1.5) + 1.5 = 2.0$ m(Ans)

(b) Upper edge is 2.5 m below water surface

Total pressure force (F) = $\rho g A \bar{h}$

$= 1000 \times 9.81 \times (3 \times 2) \times (4.0)$

= 235440 N(Ans)

Centre of pressure

$I_G = 4.5$, A= 6, $\bar{h} = 4.0$

$h^x = (I_G/A\,\bar{h}) + \bar{h}$

$= 4.5/(4.5 \times 6.0) + 4.0 = 4.1875$m (Ans)

3.4 BUOYANCY:

When a body is immersed in a liquid, an upward force is exerted by the fluid on the body. This upward force is equal to the weight of the fluid displaced by the body and is called force of buoyancy or simply buoyancy.

CENTRE OF BUOYANCY

- It is defined as the point through which force of buoyancy is supposed to act.
- As the force of buoyancy is a vertical force and equal to the weight of the fluid displaced by the body, the centre of buoyancy will be the centre of gravity of displaced liquid.

BFST, Asurali, Bhadrak

3.4 ARCHIMEDES PRINCIPLE

It states that "The upward buoyant force that is exerted on a body immersed in a fluid, whether partially or fully submerged, is equal to the weight of the fluid that the body displaces and acts in the upward direction at the centre of mass of the displaced fluid".

METACENTRE

- It Is defined as the point about which a body starts oscillating when a body is tilted by a small angle.
- The meta-centre may also be defined as the point at which the line of action of the force of buoyancy will meet the normal axis of the body when the body is given a small angular displacement.

3.4 METACENTRIC HEIGHT

The distance between the centre of gravity and the metacentre of a floating body, as of a vessel. Thus, metacentric height is equal to the distance between G and M.

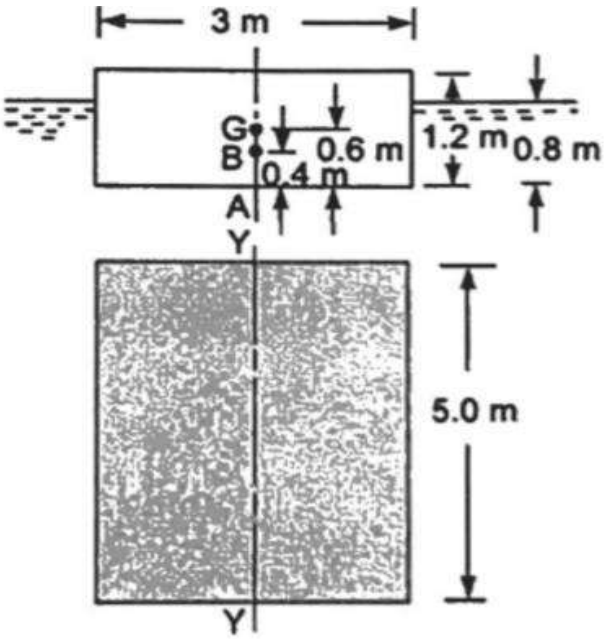

PROBLEM

A rectangular pontoon is 5 m long, 3 m wide and 1.20 m high. The depth of immersion of the pontoon is 0.80 m in sea water. If the centre of gravity is 0.6 m above the bottom of the pontoon, determine the meta centric height. The density for sea water = 1025 kg/m^3.

Solution

Dimension of pontoon = 5m × 3m × 1.20m

Depth of immersion = 0.8m

Distance AG = 0.6 m

Distance AB= 1/2×depth of immersion

= 1/2×0.8 = 0.4m

Density of sea water = 1025 kg/m_3

Meta-centre height GM, given by GM = I/V – BG

I = 1/12 × 5 × 3^3 = 45/4 m^4

V = volume of the body submerged in water

= 3×0.8×5.0 = 0.2 m

BG = AG-AB = 0.6 – 0.4 = 0.2m

GM = (45/4) × (1/12.0) – 0.2 = 0.7375m (Ans)

3.5 CONCEPT OF FLOATION

- A submerged body Is said to be stable if it comes back to its original position after a slight disturbance.
- The relative position of the centre of gravity and centre of buoyancy of the body determines the stability of a submerged body.

STABILITY OF A FLOATING BODY

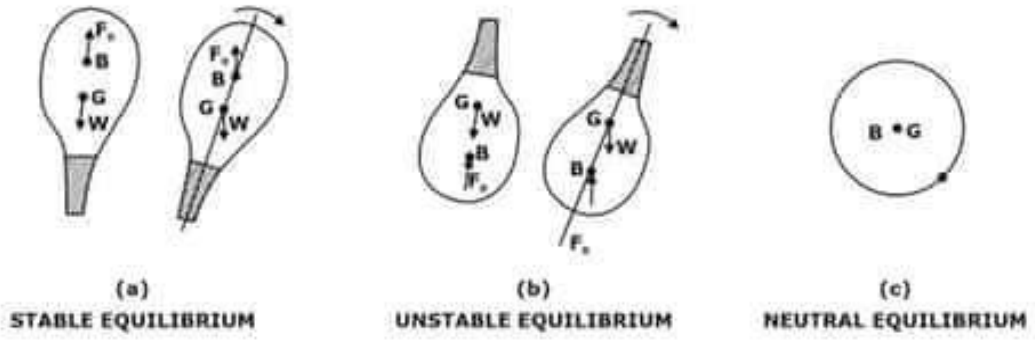

The position of centre of gravity and centre of buoyancy in case of a completely submerged body are fixed. Consider a balloon, which is completely submerged in air. Let the lower portion of the balloon contains heavier material, so that its centre of the gravity is lower than its centre of buoyancy as shown in fig.

Let the weight of the balloon is W. the weight W is acting through G, vertically in the downward direction, while the buoyancy force F_b is acting vertically up, through B. for equilibrium of the balloon W= F_b, if the balloon is given an angular displacement in clock wise direction as shown in fig. (A), then W and F_b constitute a couple acting in the anti-clock wise direction and brings the balloon in original position. Thus, the balloon in the position as shown in fig (a) is in stable equilibrium.

(a) **Stable equilibrium:** when W = F_B and point B is above G, the body is said to be in stable equilibrium**.**
(b) **Unstable equilibrium:** if W = F_B, but the centre of buoyancy (B) is below the centre of gravity(G) the body is in unstable equilibrium:
(c) **Neutral equilibrium**: if W = F_B, and B and G are at the same point, as shown in fig. C the body is said to be neutral equilibrium.

POSSIBLE SHORT TYPE QUESTIONS WITH ANSWER

Q-1) State Archimedes principle. (S-2018, 2019, 2022, 2023)

Ans- It states that "The upward buoyant force that is exerted on a body immersed in a fluid, whether partially or fully submerged, is equal to the weight of the fluid that the body displaces and acts in the upward direction at the centre of mass of the displaced fluid".

Q-2) Define buoyancy and metacentric height. (2019-S)

Buoyancy -When a body is immersed in a liquid, an upward force is exerted by the fluid on the body. This upward force is equal to the weight of the fluid displaced by the body and is called force of buoyancy or simply buoyancy.

Metacentric height- The distance between the centre of gravity and the metacentre of a floating body, as of a vessel. Thus, metacentric height is equal to the distance between G and M.

3. Define Hydrostatic Pressure. (S-2024)

Ans: Hydostatic pressure is the pressure exerted by a fluid at rest due to the force of gravity. It increases with depth and is given by the formula:

$$\boldsymbol{P = \rho g h}$$

4. Define Meta centre and metacentric height. (S-2023)

Ans: **Meta Centre:** (i) It Is defined as the point about which a body starts oscillating when a body is tilted by a small angle.

(ii) The meta-centre may also be defined as the point at which the line of action of the force of buoyancy will meet the normal axis of the body when the body is given a small angular displacement.

Metacentric height: The distance between the centre of gravity and the metacentre of a floating body, as of a vessel. Thus, metacentric height is equal to the distance between G and M.

5. Define Buoyancy and Centre of Buoyancy. (S-2023)

Ans: **Buoyancy**: When a body is immersed in a liquid, an upward force is exerted by the fluid on the body. This upward force is equal to the weight of the fluid displaced by the body and is called force of buoyancy or simply buoyancy.

Centre of Buoyancy:

- It is defined as the point through which force of buoyancy is supposed to act.
- As the force of buoyancy is a vertical force and equal to the weight of the fluid displaced by the body, the centre of buoyancy will be the centre of gravity of displaced liquid.

POSSIBLE LONG TYPE QUESTIONS

Q-1) A rectangular plane surface is 4m wide and 6m deep. It lies in vertical plane in water. Determine the total pressure and position of centre of pressure on the plane surface when its upper edge is horizontal and-

(i) Coincides with water surface
(ii) 2.5m below the water surface. (2018-S)

Q-2) explain briefly about stable, unstable and neutral equilibrium of floating. (2019-S)

Q-3) A Rectangular plate 3m long and 1m wide is immersed vertically in water in such a way that its 3m side is parallel to the water surface and is 1m below it. Calculate (I) total pressure on plate (ii) position of centre of pressure. (2019-S)

Q-4) A block of wood of specific gravity o.8 floats in water. Determine the metacentric height of block if its size is 4m×2m×1.6m. (2019-S)

BEST, Asurali, Lucknow

CHAPTER NO.-04

KINEMATIC OF FLOW

LEARNING OBJECTIVE

4.1 Types of fluid flow

4.2 Continuity equation (Statement and proof for one dimensional flow)

4.3 Bernoulli's theorem (Statement and proof) Applications and limitations of Bernoulli's theorem (Venturi meter, pitot tube)

4.4 Solve simple problems

INTRODUCTION

Kinematics of flow is the branch of fluid mechanics which deals with the study of fluid motion without consideration of any forces causing motion is called fluid kinematics.

4.1 Types of Flow

Fluid flows are classified as:

(1) Steady and unsteady flow
(2) Uniform and non-uniform flow
(3) Laminar and turbulent flow
(4) Compressible and incompressible flow
(5) Rotational and irrotational flow
(6) Ideal and real flow
(7) One-, two- and three-dimensional flow

1. Steady And Unsteady Flow

- Steady flow is that type of flow in which fluid parameters (velocity, pressure, density, etc.) at any point in fluid flow field do not change with respect to time.
- Mathematically,

$$(\Delta V/\Delta t)_{x, y, z} = (\Delta P/\Delta t)_{x, y, z} = (\Delta \rho/\Delta t)_{x, y, z} = 0$$

- Unsteady flow is that type of flow in which fluid parameters (velocity, pressure, density, etc.) at any point in fluid flow field changes with respect to time.
- Mathematically,

$$(\Delta V/\Delta t)_{x, y, z\, z} \neq 0 \quad (\Delta P/\Delta t)_{x, y, z\, z} \neq 0 \quad (\Delta \rho/\Delta t)_{x, y, z} \neq 0$$

2. Uniform and Non-uniform flow

- Uniform flow is that type of flow in which the velocity at any given time does not change with respect to space.
- mathematically

$$(\Delta V/\Delta S)_{t = \text{constant}} = 0$$

- Non-Uniform flow is that type of flow in which the velocity at any given time does not change with respect to space.

DESI, Asurali, Bhadrak

- mathematically

$$(\Delta V/\Delta S)_{t = constant} \neq 0$$

3. **Laminar And Turbulent Flow**

- laminar flow is defined as that type of flow in which the fluid particles move along well-defined paths or stream line and all the stream lines are straight and parallel.
- Turbulent flow is defined as that type of flow in which the fluid particles move in a zigzag way
- If the Reynolds number is less than 2000, the flow is called laminar and if the Reynolds number is more than 4000 then the flow is turbulent, and if the Reynolds number is in between 2000 to 4000 the flow is either laminar or turbulent.

4. **Compressible And Incompressible Flow**

- Compressible flow is that type of flow in which the density of fluid changes from point to point or in other words density is not constant for the fluid.
- Compressible flow is that type of flow in which the density of fluid does not change from point to point or in other words density is constant for the fluid.

5. **Rotational And Irrotational Flow**

- Rotational flow is that types of flow in which the fluid particle while in moving along stream line also rotate about their own axis.
- Irrotational flow is that types of flow in which the fluid particle while in moving along stream line do not rotate about their own axis.

RATE OF FLOW OR DISCHARGE (Q)

- It is defined as the quantity of fluid flowing per second through a section of a pipe or a channel is called rate of flow or discharge.
- For an incompressible fluid (liquid) the rate of discharge is expressed as the volume of fluid flowing across the section per second.
- For compressible fluid (gas) the rate of discharge is expressed as the weight of fluid flowing across the section per second.

Consider a liquid flowing through a pipe in which

A = cross- sectional area of pipe

V = average velocity of fluid across the sectional

Then discharge $Q = A \times V$

4.2 CONTINUITY EQUATION

It states that "the mass of a fluid passing through different cross-section of a pipe, and its flow is same if no fluid is added or removed from the pipe".

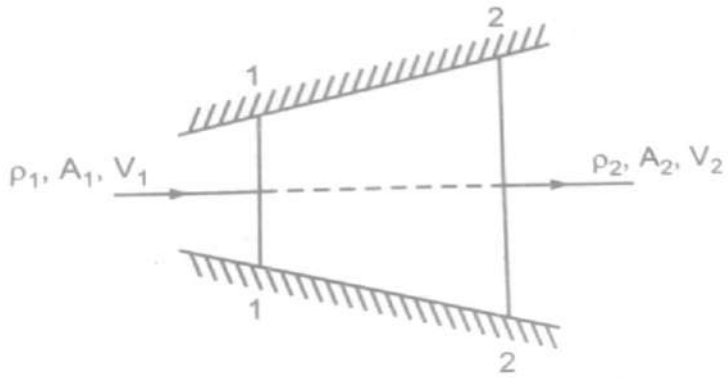

FIG. 5.13 *Fluid flowing in a pipe*

Consider two cross sections of a pipe as shown in fig.

BEST, Asurali, Bhadrak

Let, V_1 = average velocity at cross-section 1-1
A_1 = area at section 1-1
ρ_1= density of fluid at section 1-1
V_2 = average velocity at cross-section 2-2
A_2 = area at section 2-2
ρ_2= density of fluid at section 2-2

then the rate of flow in section 1-1= $\rho_1 A_1 V_1$

rate of flow in section 2-2= $\rho_2 A_2 V_2$

according to conservation of mass

Rate of flow at section 1-1 = rate of flow at section 2-2

$$\rho_1 A_1 V_1 = \rho_2 A_2 V_2$$

if the fluid is incompressible than $\rho_1 = \rho_1$ and continuity equation reduces to $A1\ V_1 = A2\ V_2$

4.3 BERNOULLI'S THEOREM

It states" in an ideal incompressible fluid when the flow is steady and continuous then the sum of potential energy, kinetic energy and pressure energy is constant along a stream line".

Mathematically

$$(P/\rho g) + (V^2/2g) + Z = \text{constant}$$

<u>Proof</u>

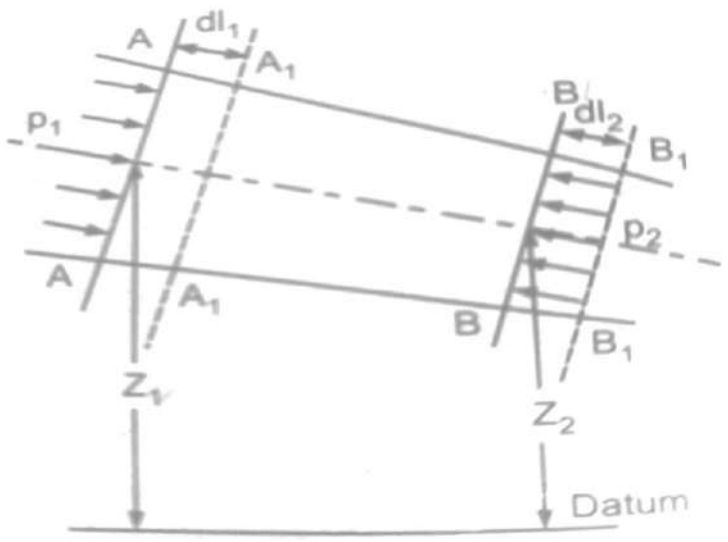

Consider an incompressible liquid is flowing through a non-uniform pipe as shown in fig. consider two sections AA and BB of the pipe. Let the pipe is running full and there is a continuity of flow between the two sections.

BEST, Asurali, Bhadrak

Let Z_1, P_1, V_1 and A_1 be the height above datum, pressure intensity, velocity and area of pipe respectively at section A.A.

Let Z, P, V and A be the corresponding quantities at section BB. let the liquid between the section AA and BB moves to position A_1A_1 and B_1B_1 in an infinitely small interval of time.

Let W be the weight of liquid between AA and A_1 A_1 or BB and B_1B_1.

As the flow is continuous

$W = (A_1dl_1)\ w = (A_2dl_2)\ w$

Where w = sp. weight of fluid.

$(A_1dl_1)\ w = W \quad \because (A_1dl_1) = W/w$ ……...(1)

$(A_2dl_2)\ w = W \quad \because (A_2dl_2) = W/w$ ……(2)

From equation (1) and (2)

We get $(A_1dl_1) = (A_2dl_2) = W/w$

Work-done by the pressure at AA is moving the liquid to A_1 A_1

$= \text{force} \times \text{distance} = (P_1\ A_1) \times dl_1 = P_1\ A_1\ dl_1$

Similarly, work done by the pressure at BB in moving the liquid to

$B_1B_1 = -\ P_2\ A_2\ dl_2$

(Minus sign shows that the direction of P_2 is opposite to P_1)

Total work done by pressure

$= P_1\ A_1\ dl_1 - P_2\ A_2\ dl_2$

$= P_1 \times (W/w) - P_2 \times (W/w)$

$= (W/w) \times (P_1 - P_2)$

BEST, Asurali, Bhaurak

Loss of potential energy= $WZ_1-WZ_2=W(Z_1-Z_2)$
Gain in kinetic energy = $W/2g(V_2^2-V_1^2)$

We know that,

Loss of potential energy + work done by pressure = gain in kinetic energy

$W(Z_1-Z_2) + (W/w) \times (P_1- P_2) = W/2g(V_2^2-V_1^2)$

$(Z_1-Z_2) +1/w (P_1-P_2) = 1/2g(V_2^2-V_1^2)$

$Z_1-Z_2 + P_1/w - P_2/w = V_2^2/2g – V_1^2/2g$

$Z_1 + V_1^2/2g + P_1/w = Z_2 + V_2^2/2g + P_2/w$

i.e., the sum of potential head, kinetic head and pressure head is constant.

4.3 VENTURI METER

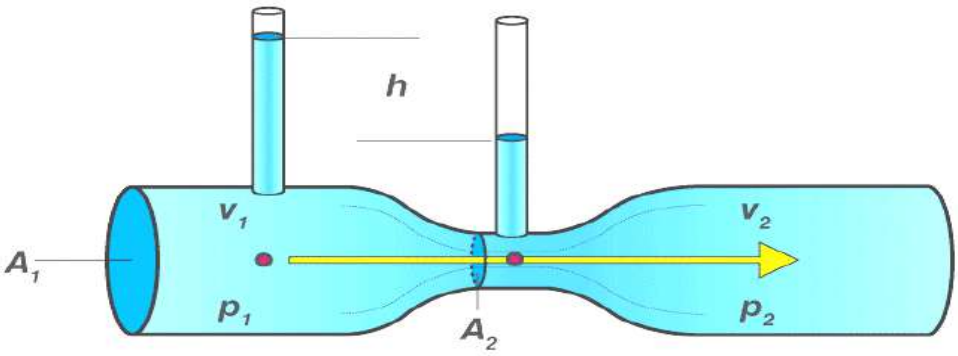

A venturi meter is a device used for measuring the rate of a flow a fluid flowing through a pipe. It consists of three parts:

(1) A short converging parts
(2) Throat
(3) Diverging part

Discharge, (Q) = $cd \frac{a1\ a2}{\sqrt{a1^2 - a2^2}} \times \sqrt{2\ g\ h}$

Where, C_d = coefficient of discharge
A_1 = area at inlet
A_1= area ai throat
h = difference in liquid level

4.3 PITOT TUBE

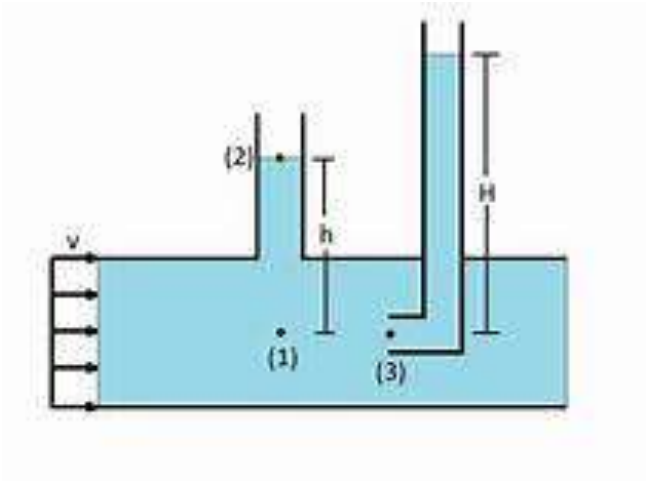

It is a device used for measuring the velocity of flow at any point in a pipe or a channel.

BEC Jirali, Bhadrak

Velocity of flow (V) = $\sqrt{(2g(H-h))}$

Problem

A pipe of diameter 400mm carries water at a velocity of 25m/s. the pressure at the points A and B are given as 29.43N/cm^2 and 22.563 N/cm^2 respectively while the datum head at A and B are 28m and 30 m. find the loss of head between A and B.

Solution

Día of pipe, D = 400mm = 0.4 m

Velocity, V = 25 m/s

P_A = 28 m

V_A = v = 25 m/s

Total energy at A, $E_A = Z_A + V_A^2/2g + P_A/w$

$= 28 + (25^2/2\times9.81) + 29.43\times10^4/(1000\times9.81)$
$= 89.85$ m

At point B, $P_B = 22.563$ N/cm^2 = 22.563×10^4 N/cm^2

Z_B = 30m

$V_B = V = V_A = 25$ m/s

Total energy at B,

$E_B = (P_B/\rho g) + (V_B^2/2g) + Z_B$

$= 22.563 \times 10^4/(1000\times9.81) + 25^2/(2\times9.81) + 30$
$= 84.85$ m

Loss of energy = $E_A - E_B$ = 89.85 - 84.85 = 5.0 m(Ans)

BEST, Asurali, Bhadrak

Problem

A horizontal venturi meter with inlet and outlet diameters 30cm and 15 cm respectively is used to measure the flow of water. The reading of differential manometer connected to the inlet and the throat is 20 cm of mercury. Determine the rate of flow. Take C_d=0.98.

Solution

Día at inlet d_1= 30cm

Area at inlet $a_1 = \pi/4\ d_1^2 = 706.85\ cm^2$ c_d

Día at throat d_2= 15 cm

Area at throat $a_2 = \pi/4\ d_2^2 = 176.7\ cm^2$

C_d= 0.98

Reading of differential manometer = x= 20 cm of mercury

Difference of pressure head, $h = x\ (S_h/S_o - 1)$ = 252cm of water

Discharge, (Q) = $cd \frac{a1\ a2}{\sqrt{a1^2 - a2^2}} \times \sqrt{2\ g\ h}$

= 125.756 lit/s

POSSIBLE SHORT TYPE QUESTIONS WITH ANSWER

Q.1) Define uniform and laminar flow. 2018-S

Ans- Uniform flow is that type of flow in which the velocity at any given time does not change with respect to space.

mathematically

$$(\Delta V/\Delta S)_{t = constant} = 0$$

laminar flow is defined as that type of flow in which the fluid particles move along well-defined paths or stream line and all the stream lines are straight and parallel.

Q.2) Define about non uniform flow and turbulent flow.2019-S

Non-Uniform flow is that type of flow in which the velocity at any given time does not change with respect to space.

mathematically

$$(\Delta V/\Delta S)_{t = constant} \neq 0$$

Turbulent flow is defined as that type of flow in which the fluid particles move in a zigzag way

Q.3) what is the difference between laminar flow and turbulent flow. 2019-S

BEST, Asurali, Bhadrak

laminar flow is defined as that type of flow in which the fluid particles move along well-defined paths or stream line and all the stream lines are straight and parallel.

Turbulent flow is defined as that type of flow in which the fluid particles move in a zigzag way

If the Reynolds number is less than 2000, the flow is called laminar and if the Reynolds number is more than 4000 then the flow is turbulent, and if the Reynolds number is in between 2000 to 4000 the flow is either laminar or turbulent.

Q.4) what is the function of venturimeter.2019-S

Venturi meter Is a device used to measure the rate of flow or discharge in a pipe.

POSSILE LONG TYPE QUESTIONS

Q.1) State continuity equation and prove it for one dimensional flow. (2018-S)

Q.2) water is flowing through a pipe having diameter 300mm and 200mm at bottom and upper end respectively. The intensity of pressure at bottom end is 24.525 N/cm^2 and the pressure at the upper end is 9.81 N/cm^2, determine the difference in datum head if the rate of flow through the pipe is 40lit/sec. (2018-S)

Q.3) Water flows through a 300mm x 150mm horizontal venturi meter at the rate of 0.04 m^3/sec. A differential manometer with gauge liquid of specific gravity of 1.25 indicates a deflection of 1.05m. calculate the coefficient of discharge for the venturi meter. (2019-S)

Q.4) What Is pitot tube. Why it is used. Derive an expression for velocity of liquid flow at any point in a pipe by using pitot tube. (2019-S)

BEST, Asurali, Bhadrak

CHAPTER NO.-05

ORIFICES, NOTCHES & WEIRS

LEARNING OBJECTIVE

5.1 Define orifice

5.2 Flow through orifice

5.3Orifices coefficient & the relation between the orifice coefficients

5.4 Classifications of notches & weirs

5.5 Discharge over a rectangular notch or weir

5.6 Discharge over a triangular notch or weir

5.7 Simple problems on above

5.1-ORIFICE

- Orifice is a small opening of any cross-section (such as circular, triangular, rectangular etc.) on the side or at the bottom of a tank, through which a fluid is flowing.
- It is used for measuring the rate of flow or discharge.

Classification of orifices

The orifices are classified on the basis pf their size, shape, nature of discharge and shape of the upstream edge. The following are the important classifications-

(1) The orifices are classified as small orifice or large orifice depending upon the size of the orifice and head of liquid from the centre of the orifice. If the head of liquid from the centre of orifice is more than five times the depth of orifice, the orifice is called small orifice. And if the head of the liquids is less than five times the depth of orifice, it is known as large orifice

(2) The orifices are classified as (I) circular orifices, (ii) triangular orifices, (iii) rectangular orifices (iv) square orifices depending upon their cross-sectional areas.

(3) The orifices are classified as (I) sharp edged orifice, (ii) bell-mouthed orifice depending upon the upstream edge of the orifices.

(4) The orifices are classified as (I) free discharging orifices and (ii) drowned or submerged orifices depending upon the nature of discharge.
The sub-merged orifices are further classified as (a) fully sub-merged orifices and (b) partially sub- merged orifices.

BEST, Asurali, Bhadrak

Flow Through an Orifice

Consider a tank fitted with a circular orifice in one of its sides as shown in fig. let H be the head of liquid above the centre of the orifice. The liquid flowing through the orifice forms a jet of liquid whose area of cross-section is less than that of orifice. The area of jet of fluid goes on decreasing and at a section CC, the area is minimum. This section is called vena-contracta. Beyond this section the jet diverges and is attracted to the downward direction by the gravity.

Consider two points 1 and 2 as shown in figure. Point 1 is inside the tank and point 2 is vena-contracta.

Let the flow is steady and at a constant head H. by applying Bernoulli's equation at point 1 and 2.

$$Z_1 + V_1^2/2g + P_1/w = Z_2 + V_2^2/2g + P_2/w$$

But, $Z_1 = Z_2$

$$V_1^2/2g + P_1/w = V_2^2/2g + P_2/w$$

Now, $P_1/w = H$

$P_2/w = 0$ (atmospheric)

V_1 is very small in comparison to V_2 as the area of the tank is very large as compared to the area of the jet of the liquid.

$$H + 0 = 0 + V_2^2/2g$$

$$V_2 = \sqrt{2gH}$$

This is the theoretical velocity. Actual velocity will be less than this value.

Orifice Co-Efficient

The hydraulic coefficients are-

(1) co-efficient of velocity, C_v
(2) co-efficient of contraction, C_c
(3) co-efficient of discharge, C_d

Co-Efficient of Velocity, C_v

- It is defined as the ratio between actual velocity of a jet of liquid at vena-contracta to the theoretical velocity of jet.
- It is denoted by C_V.

  Mathematically

  C_V = actual velocity of jet at vena- contracta / theoretical velocity

BEST, Asurali, Bhadrak

$= \frac{V}{\sqrt{2gH}}$

Where, V= actual velocity

$\sqrt{2gH}$ = theoretical velocity

The value of C_v varies from 0.95 to 0.99.

Co-Efficient of Contraction, C_c

- It is defined as the ratio of the area of the jet at vena-contracta to the area of orifice.
- It is denoted by C_C.
- Let a = area of orifice

  a_c = area of jet at vena-contarcta

  then, C_C = area of jet at vena-contarcta / area of orifice

  $= a_c/a$

  The value of C_C varies from 0.61 to 0.69 depending upon the shape and size of orifice.

Co-Efficient of Discharge, C_d

- It is defined as the ratio between the actual discharge from an orifice to the theoretical discharge from an orifice.
- It is denoted by C_d.
- Mathematically, $C_d = \frac{Q}{Qth}$

  C_d = actual area × actual velocity/ (theoretical area × theoretical velocity)

  = (actual area/theoretical velocity) × (actual velocity × theoretical velocity)

$C_d = C_v \times C_c$

The value of C_d varies from 0.61 to 0.65.

Notches And Weirs

- A notch is a device used for measuring the rate of flow of a liquid through a small channel or a tank.
- It may be defined as an opening in the side of a tank or a small channel in such a way that the liquid surface in the tank or channel is below the top edge of the opening.
- A weir is a concrete or masonry structure, placed in an open channel over which the flow occurs. It is generally in the form of vertical wall, with a sharp edge at the top, running all the way across the open channel.
- The notch is of small size while weir is a bigger size. Notch generally made of metallic plate while the weir is made of concrete or masonry structure.

5.4 Classification of Notches and Weirs

BEST, Asurali, Bhadrak

The notches are classified as:

(1) According to the shape of the opening:
   a. Rectangular notch
   b. Triangular notch
   c. Trapezoidal notch
   d. Stepped notch

(2) According to the effect of the sides of the nappe:
   a. Notch with end concentration.
   b. Notch without end concentration.

Weirs are classified as follows:

(1) According to the shape of the opening
   a. Rectangular weir
   b. Triangular weir
   c. Trapezoidal weir

(2) According to the shape of the crest:
   a. Sharp crested weir
   b. Broad crested weir
   c. Narrow crested weir
   d. Ogee shaped weir

(3) According to the effect of sides on the emerging nappe.

   a. Weir with end contraction
   b. Weir without end concentration

5.5 DISCHARGE OVER RECTANGULAR NOTCH OR WEIR

The discharge over rectangular notch and weir is the same.

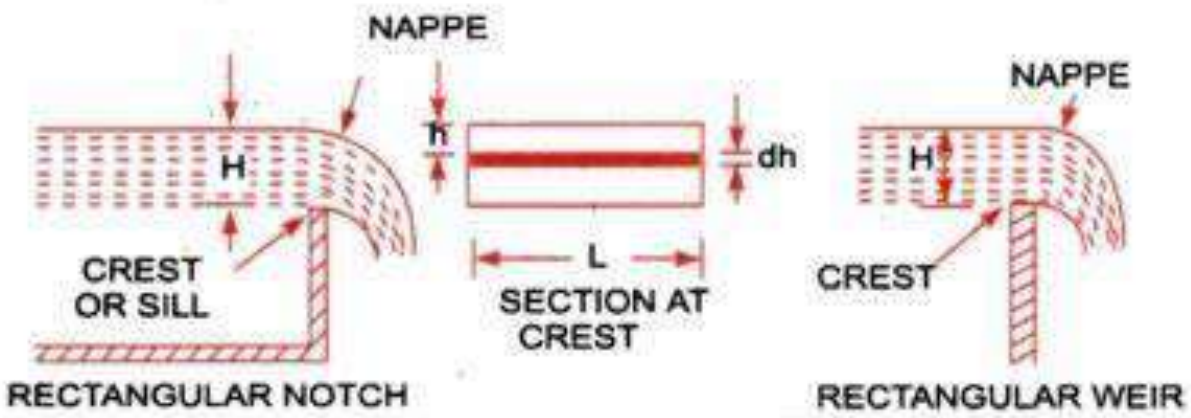

Now, let us consider that we have channel carrying water and let us think a rectangular notch or weir with this channel as displayed here in above figure.

ICT, Asurali, Bhadrak

We have following data from above figure and these data are as mentioned here.
H = Head of water over the crest
L = Length of the rectangular notch or weir
Let us consider one elementary horizontal strip of water of thickness dh and length L as displayed in above figure.
dh = Thickness of elementary horizontal strip of water flowing over the rectangular notch or weir
h = Depth of elementary horizontal strip of water flowing over the rectangular notch or weir
C_d = Co-efficient of discharge

Area of elementary horizontal strip of water = L x dh

We will determine the value of discharge dQ through the elementary horizontal strip of water. After securing the expression for discharge through the elementary horizontal strip, we will integrate the expression between the limit 0 to H and we will have the expression for the discharge over a rectangular notch or weir.

$$dQ = C_d \text{ x Area of strip x Theoretical velocity}$$
$$= C_d \text{ x L x dh x } \sqrt{2gH}$$

Total discharge i.e., Q over a rectangular notch and weir

$$Q = \int_0^H Cd \text{ x L x } \sqrt{2gH} \text{ x dh}$$
$$= Cd \text{ x L x } \sqrt{2g} \int_0^H h^{\frac{1}{2}} dh$$
$$= Cd \text{ x L x } \sqrt{2g}\, H^{3/2}$$

5.6 Discharge Over Triangular Notch or Weir

The expression of the discharge over a triangular notch or over a weir will be same.

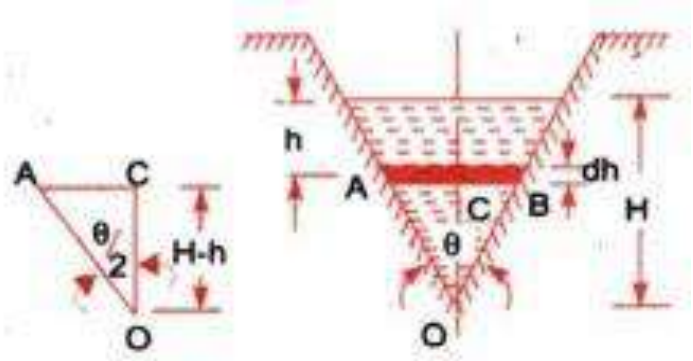

Now, let us consider that we have channel carrying water and let us think a triangular notch or weir with this channel as displayed here in following figure.

We have following data from above figure and these data are as mentioned here
H = Head of water above the V-notch
θ = Angle of notch

Let us consider one elementary horizontal strip of water of thickness dh and at a depth of h from free surface of water as displayed here in above figure.

BEST Asurali, Bhadrak

dh = Thickness of elementary horizontal strip of water flowing over the triangular notch or weir
h = Depth of elementary horizontal strip of water from free surface of water
C_d = Co-efficient of discharge

We will determine the value of discharge dQ through the elementary horizontal strip of water. After securing the expression for discharge through the elementary horizontal strip, we will integrate the expression between the limit 0 to H and we will have the expression for the discharge over entire triangular notch or weir.

dQ = C_d x Area of strip x Theoretical velocity

Area of strip
First, we will secure the value of area of horizontal elementary strip

$$\tan \theta/2 = \frac{AC}{OC} = \frac{AC}{(H-h)}$$

$$AC = (H-h) \tan \theta/2$$

$$\text{Width of strip} = AB = 2AC = 2(H-h) \tan \theta/2$$

$$\text{Area of strip} = 2(H-h) \tan \theta/2 \text{ X } dh$$

Now we will secure here the expression for

$$= 2 \times C_d \times \tan \frac{\theta}{2} \times \sqrt{2g} \left[\frac{2}{3} H.H^{3/2} - \frac{2}{5} H^{5/2} \right]$$

$$= 2 \times C_d \times \tan \frac{\theta}{2} \times \sqrt{2g} \left[\frac{2}{3} H^{5/2} - \frac{2}{5} H^{5/2} \right]$$

$$= 2 \times C_d \times \tan \frac{\theta}{2} \times \sqrt{2g} \left[\frac{4}{15} H^{5/2} \right]$$

$$= \frac{8}{15} C_d \times \tan \frac{\theta}{2} \times \sqrt{2g} \times H^{5/2}$$

For a right-angled V-notch, if $C_d = 0.6$

$$\theta = 90°, \quad \therefore \quad \tan \frac{\theta}{2} = 1$$

Discharge $$Q = \frac{8}{15} \times 0.6 \times 1 \times \sqrt{2 \times 9.81} \times H^{5/2}$$

$$= 1.417 \, H^{5/2}$$

5.7 PROBLEM

The head of water over an orifice of diameter 100mm is 10m. the water is coming out from the orifice is collected in a circular tank of diameter 1.5m. the rise of water level in this tank is 1.0m in 25 seconds. Also, the co-ordinates of a point on the jet, measured from vena-contracta are 4.3m horizontal and 0.5m vertical. Find the coefficients, C_d, C_v, C_c.

<u>Solution</u>

<u>Data given</u>

Head, H = 10m

Día of orifice, d = 100 mm = 0.1m

Bhadrak

Area of orifice, a = 0.007853 m^2

Día of measuring tank, D = 1.5 m

Area of the tank, A = 1.767 m^2

Rise of water level, h = 1m

In time = 25 sec

Horizontal distance, x = 4.3 m

Vertical distance, y = 0.5 m

Now theoretical velocity, $V_{th} = \sqrt{2gH} = \sqrt{2X9.81X10}$= 14m/s

Theoretical discharge, $Q_{th} = V_{th}$ x area of orifice

= 14 x 0.007854 = 0.1099 m^3/s

Actual discharge, Q_{act} = A x $\frac{H}{t}$ = 1.767 x $\frac{1.0}{25}$= 0.07068

$C_d = \frac{Qact}{Qth}$ = 0.07068 / 0.1099 = 0.643 (Ans)

Co-efficient of velocity, C_v = x / $\sqrt{4yH}$= 4.3 / $\sqrt{4X\ 0.5X10}$

= 0.96 Ans

Co-efficient contraction $C_c = \frac{Cd}{Cv}$= 0.643/ 0.96 = 0.669(Ans)

POSSIBLE SHORT TYPE QUESTIONS WITH ANSWER

1. Define orifice and notch.

- Ans Orifice is a small opening of any cross-section (such as circular, triangular, rectangular etc.) on the side or at the bottom of a tank, through which a fluid is flowing.
- It is used for measuring the rate of flow or discharge.

POSSIBLE LONG TYPE QUESTION

1. Define orifice coefficients and establish the relation between them.
2. Derive an expression for discharge over rectangular orifice.
3. Derive an expression for discharge over triangular orifice.

BEST, Asurali, Bhadrak

CHAPTER NO. - 06

FLOW THROUGH PIPE

LEARNING OBJECTIVE

6.1 Definition of pipe.

6.2 Loss of energy in pipes.

6.3 Head loss due to friction: Darcy's and Chezy's formula (Expression only)

6.4 Solve Problems using Darcy's and Chezy's formula.

6.5 Hydraulic gradient and total gradient line

6.1 Definition of Pipe

Pipe is a closed conduit which is used to convey fluid i.e. liquids and gases.

6.2 Loss of Energy in Pipes

When a fluid is flowing through a pipe, the fluid experiences some resistance due to which some of the energy of fluid is lost. This loss of energy is classified as:

Major energy losses: The viscosity causes loss of energy in the flows, which is known as frictional loss or major energy loss and it is calculated by the following formula;

(a)Darcy-weisbach formula (b) Chezy's formula

Minor energy losses: The loss of energy due to change of velocity of the flowing fluid in magnitude or direction is called minor loss of energy**.** The minor loss of energy includes the following cases-

a. Sudden expansion of pipe
b. Sudden contraction of pipe
c. Bending in pipe
d. Pipe fittings

6.3 Head Loss Due to Friction

(a) Darcy-weisbach formula

The loss of head can be measured by the following equations

$$h_f = \frac{4FLV^2}{2gd}$$

Where hf = Loss of head due to friction

f = Co-efficient of friction which is a function of Reynolds number

BEST, Asurali, Bhadrak

$f = 64/R_e$ (for Re <2000) (laminar flow)

$= 0.079/ R_e^{1/4}$ for R_e varying from 4000 to 10^6 (turbulent flow)

L = Length of pipe

V = mean velocity of flow

D = Diameter of pipe

(b) Chezy's formula

$$h_f = \frac{\bar{f}}{\rho g} X \frac{P}{A} X L X V^2$$

Where,
hf = loss of head due to friction
P = perimeter of pipe
A = area of cross section of pipe
L = length of pipe
V = mean velocity of flow

Now the ratio of A/p = (area of flow/wetted perimeter) is called hydraulic mean depth. It is denoted by m.

Hydraulic mean depth, $m = \frac{A}{P} = \frac{d}{4}$

$$V = C\sqrt{mi}$$

6.4 problem

Find the head lost due to friction in a pipe of diameter 300mm and length 50m through which water is flowing at a velocity of 3m/s using (i) Darcy weisbach (ii) Chezy's Formula (c=60)

(Take V=0.01 stoke (for water))

Solution:

Given: Diameter of the pipe, d = 300mm (divide by '1000' to convert it from 'mm' to 'm')

Diameter d=0.3 m

Length, L= 50m

Velocity, v=3m/s

Kinematic Viscosity, V=0.01stoke

V=0.01$cm2/s$

BEST, Asurali, Bhadrak

V=0.01×10^{-4}m^2/s

By Darcy's Formula,

$$h_f = \frac{4FLV^2}{2gd}$$

we know co-efficient of friction

f=0.079Re

∴ Re = V × dv = 3.0×0.300.01×10^{-4}

Re=9×10^5

∴ f=0.079(9×105)14

F =2.56×10−3

or f=0.00256

Therefore, Head lost, hf=4×0.00256×50×320.3×2.0×9.81

hf=782.87×10−3

hf=0.7828m

Now by using Chezy's formula: -

V = C$\sqrt{mi}$

where, c=60, m=d/4=0.304=0.075m

3=60 √0.075……(I)

I=(360)2×10.075.....(ii)

By equating, we get

I=0.333

But, I=hfL

∴,0.333=hf50

∴hf=1.665m

BEST, Asurali, Bhadrak

6.5 HYDRAULIC GRADIENT LINE

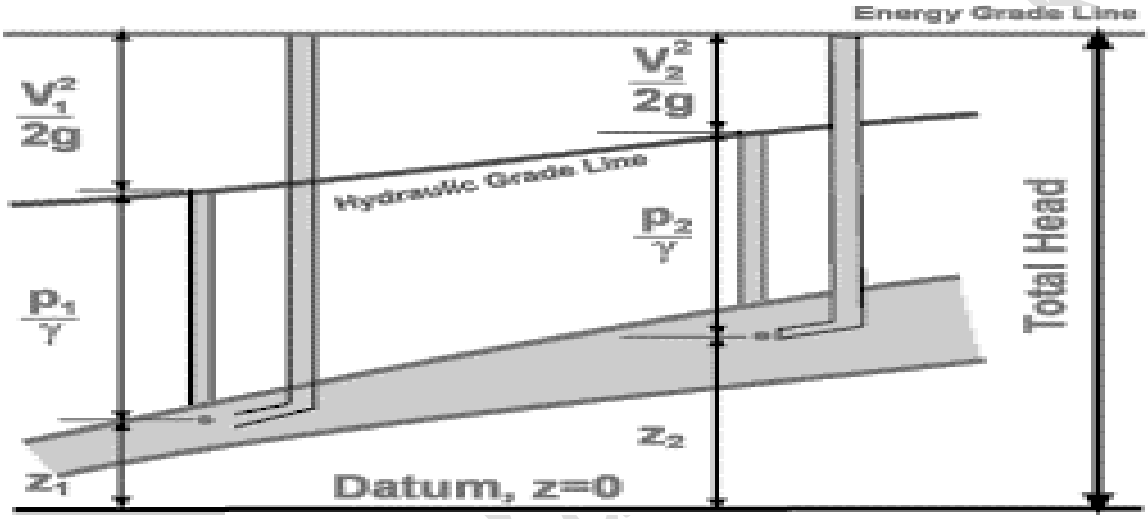

Hydraulic gradient line is basically defined as the line which will give the sum of pressure head and datum head or potential head of a fluid flowing through a pipe with respect to some reference line.

Hydraulic gradient line = Pressure head + Potential head or datum head

$$H.G.L = P/\rho g + Z$$

Where,
H.G.L = Hydraulic gradient line
$P/\rho g$ = Pressure head
Z = Potential head or datum head

6.5 TOTAL ENERGY LINE

Total energy line is basically defined as the line which will give the sum of pressure head, potential head and kinetic head of a fluid flowing through a pipe with respect to some reference line.

Total energy line = Pressure head + Potential head + Kinetic head

$$H.G.L = P/\rho g + Z + V^2/2g$$

Where,
T.E.L = Total energy line
$P/\rho g$ = Pressure head
Z = Potential head or datum head
$V^2/2g$ = Kinetic head or velocity head

Relation between hydraulic gradient line and total energy line

$H.G.L = E.G.L - \frac{V^2}{2g}$

POSSIBLE SHORT TYPE QUESTIONS WITH ANSWER

1. Define hydraulic gradient line.
   Ans-Hydraulic gradient line is basically defined as the line which will give the sum of pressure head and datum head or potential head of a fluid flowing through a pipe with respect to some reference line.
2. Define pipe and hydraulic mean depth.

Ans-Pipe- it is a closed conduit which is used to carry fluid under pressure.
Hydraulic mean depth- it is defined as the area of flow section divided by the top water surface width.

POSSIBLE LONG TYPE QUESTIONS

1. Write down the expression of loss of energy due to friction according to Darcy's formula and Chezy's formula with proper notation.
2. Write in brief about Froude's law of fluid friction.
3. Find the head lost due to friction in a pipe of diameter 200mm and 300mm length through which water is flowing with a velocity of 5m/s using-
   i. Darcy's formula
   ii. Chezy's formula, take C = 50 and f = 0.0079

BEST, Asurali, Bhadrak

CHAPTER NO. – 07

IMPACT OF JET

LEARNING OBJECTIVE

7.1 Impact of jet on fixed and moving vertical flat plates

7.2 Derivation of work done on series of vanes and condition for maximum efficiency.

7.3 Impact of jet on moving curved vanes, illustration using velocity triangles, derivation of work done, efficiency.

Introduction

The liquid comes out in the form of a jet from the outlet of the nozzle fitted in the outlet of the pipe through which the liquid is flowing under pressure. if some plate, which may be fixed or moving is placed in the path of the jet, a force is exerted by the jet on the plate. This force exerted by the jet on the plate is called impact of jet.

7.1 Impact of Jet on Fixed Plate When the Plate Is Vertical to The Jet

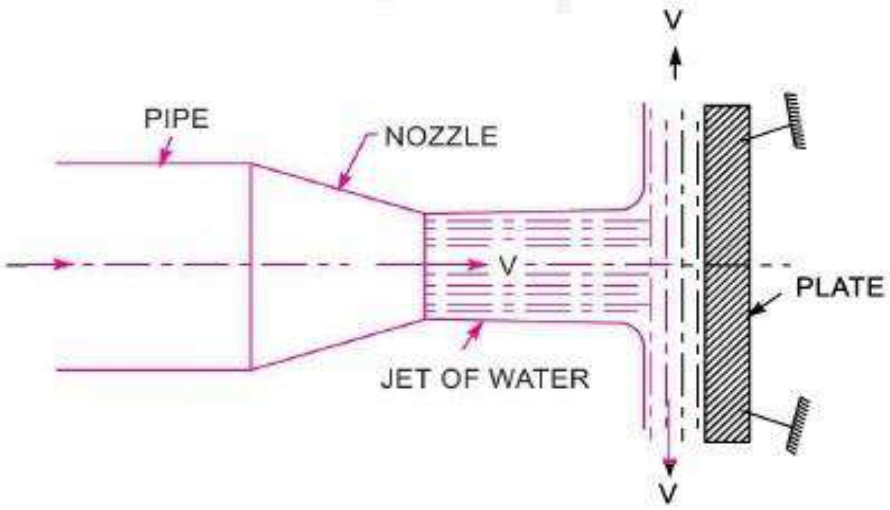

Consider a jet of water coming out of the nozzle, strikes a flat vertical plate as shown in the Figure 1.

let,
ρ = density of water
a = area of jet = $\frac{\pi}{4}d^2$
V= absolute velocity of jet

The jet after striking the plate will move along the plate. But the plate is right angles to the jet. Hence the jet after striking will get deflected by 90°. Hence the component of the velocity of the jet, in the direction of the jet, after striking will be zero.

The force exerted by the jet on the plate in the direction of the jet.

$$= \frac{\text{initial momentum} - \text{final momentum}}{\text{time}}$$

$$= \frac{mass(initial\ velocity - final\ velocity)}{time}$$

$$= \frac{mass}{time}(\text{initial velocity} - \text{final velocity})$$

$$= \rho av(V-0)$$

$$= \rho av^2$$

For deriving the above equation, we have taken initial velocity minus final velocity and not final velocity minus initial velocity. If the force exerted on the jet is to be calculated then final minus the initial velocity is taken. But if the force exerted by the jet on the plate is to calculated, then initial velocity minus the final velocity is taken.

7.1 Impact of Jet on Moving Plate When the Plate Is Vertical to The Jet

Consider, a jet of water strikes the flat moving plate moving with a uniform velocity away from the jet.

V=Velocity of jet
U = velocity of flat plate
Relative velocity of jet w.r.t plate = V-U

Mass of water striking/ sec on the plate = ρa (V - U)
Force exerted by jet on the moving plate in the direction of jet
F_X = Mass of water striking/ sec x [Initial velocity – Final velocity]

$= \rho a (V - U) [(V - U) – 0]$

$= \rho a (V - U)^2$

In this case, work is done by the jet on the plate as the plate is moving,
Work done by the jet on the flat moving plate

= Force x Distance in the direction of force/ Time

$= F_X \times U = \rho a (V - U)^2 U$

Problem No.-01

Water is flowing through a pipe at the end of which a nozzle is fitted. The diameter of nozzle is 100 mm, and the head of water at the centre nozzle is 100 mm. find the force exerted by the jet of water on a fixed vertical plate. The coefficient if velocity is given as 0.95.

solution

given data

diameter of nozzle, d = 100mm = 0.1 m
head of water, H = 100m

BESTI, Asurali, Bhadrak

coefficient of velocity, $C_v = 0.95$
area of the nozzle, $a = 0.007854m^2$
theoretical velocity of jet,
$V_{th} = \sqrt{(2gh)} = \sqrt{(2 \times 9.81 \times 100)} = 44.294m/s$
C_v = actual velocity/ theoretical velocity
Actual velocity = C_v x theoretical velocity
= 0.95 x 44.294 = 42.08m/s
$F = \rho av^2 = 1000 \times 0.007854 \times 42.08^2 = 13907.2$ N = 13.9 KN(Ans)

7.1 Force Exerted by A Jet on A Stationary Inclined Flat Plate:

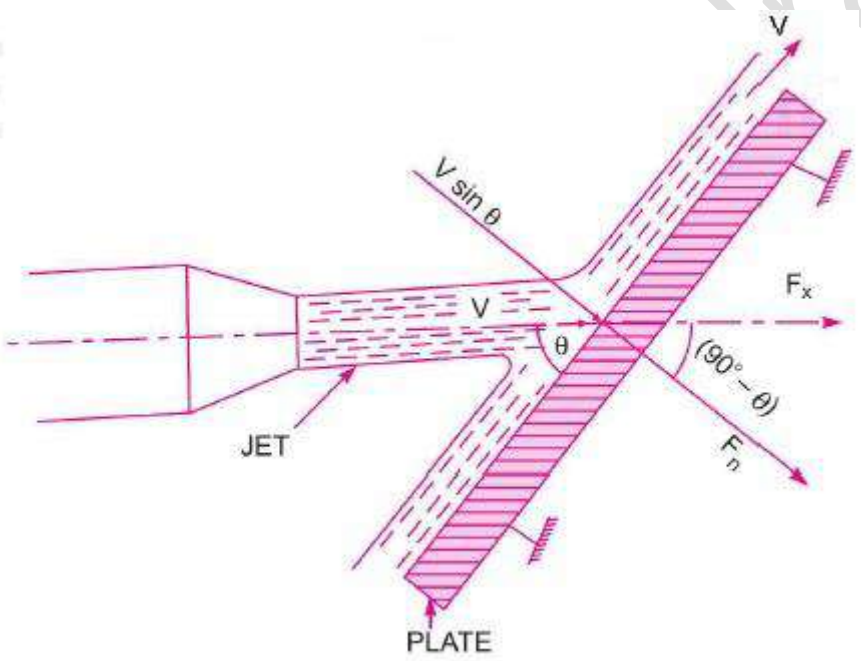

Let a jet of water, coming out from the nozzle; strike an inclined flat plate as shown in the figure.2.

Let,

a = area of jet = $(\pi/4)d^2$
v = velocity of the jet in the direction of X
θ = Angle between the jet and the plate

then mass of water per second striking the plate = ρav

If the plate is assumed smooth and if it is assumed that there is no loss of energy due to the impact of the jet, then the jet will move over the plate after striking with a velocity equal to initial velocity i.e., with a velocity V.

Let find the force exerted by the jet on the plate in the direction normal to the plate. Let this force is represented by F_n

then, F_n = Mass of the jet striking per second [initial velocity of the jet before striking in the direction of n - final velocity of the jet after striking in the direction of n]

$F_n = \rho av\ [\ v \sin\theta - 0] = \rho av^2 \sin\theta$

If the force can be resolved into two components, one in the direction of the jet and the other perpendicular to the direction of the flow. Then we have,

$F_x = \rho av^2 \sin\theta$

(Along the direction of the flow) and

$F_y = \rho av^2 \sin\theta \cos\theta$

(Perpendicular to flow

7.1 Force Exerted by A Jet on A Moving Inclined Flat Plate:

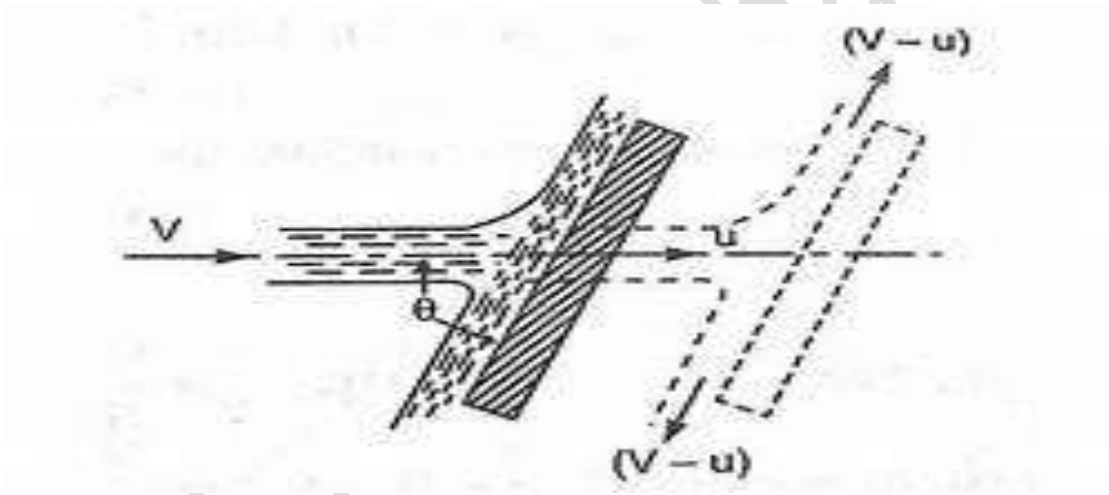

Consider, a jet of water strikes the flat moving plate moving with a uniform velocity away from the jet.

v = Velocity of jet
u = velocity of flat plate
Relative velocity of jet w.r.t plate = v – u
If the plate is smooth, it is assumed that the loss of energy due to impact of jet is zero, then the jet of water leaves the inclined plate with a velocity (V – u).
force exerted by jet on the inclined plate in the direction normal to the jet

F_n = Mass of water striking/ sec x [Initial velocity – Final velocity]

$= \rho a\ (V - u)\ [(V - u) \sin - 0]$

$= \rho a\ (V - u)^2 \sin$

This normal force can be resolved into two components one in the direction of jet and other perpendicular to the direction of jet

Component of Fn in the direction of jet.
$F_x = \rho a (V - u)^2 \sin^2\theta$

Component of Fn in the direction perpendicular to the direction of jet
$F_y = \rho a (V - u)^2 \sin\theta \cos\theta$

Work done by the jet on the flat moving plate

= Force x Distance in the direction of force/ Time
$= \rho a (V - u)^2 \sin^2\theta \times u$

7.2 FORCE EXERTED BY THE JET OF WATER ON SERIES OF VANES

Let,

v = Velocity of jet

a = area of x-section of jet.

u = velocity of vane

In this, mass of water coming out from the nozzle is always in constant with plate. When all plates are considered.

BEST, Asurali, Bhadra

Mass of water striking/s w.r.t plate = $\rho a V$
Jet strikes the plate with a velocity = $V - u$

Force exerted by the jet on the plate in the direction of motion of plate = Mass/sec x (Initial velocity – Final velocity)

Work done by the jet on the series of blade per second= force x distance per second in the direction of force

$= F_x \times u = \rho a V (V - u) \times u$

Kinetic energy of jet per second = $\frac{1}{2} MV^2$

$= \frac{1}{2} \rho a V \times V^2 = \frac{1}{2} \rho a V^3$

Efficiency, $\eta = \frac{\text{work done by the jet per second}}{\text{kinetic energy of jet per second}}$

$$= \frac{\rho a V(V-U) \times U}{\frac{1}{2}(\rho a V)V^2} = \frac{2U\,(V-U)}{V^2}$$

Condition for maximum efficiency,

$$V = 2U \text{ or } U = \frac{V}{2}$$

Maximum efficiency = 50%

7.3 IMPACT OF JET ON MOVING CURVED VANES

Force exerted by a jet of water on an unsymmetrical moving curved plate when the jet strikes tangentially at one of the tips

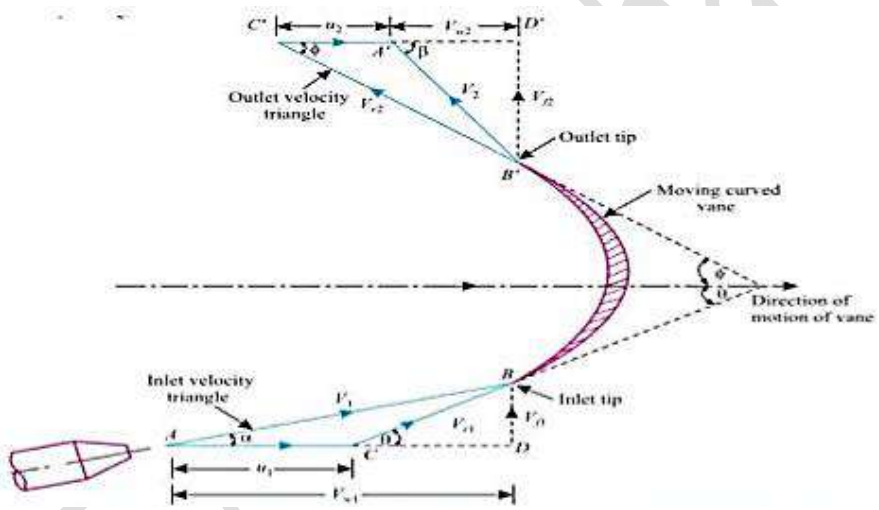

Consider a jet of water entering and leaving a moving curved vane as shown in fig.4

Let,

V_1 = Velocity of the jet at inlet

u_1 = velocity of plate at inlet

V_{r1} = relative velocity of jet and plate at inlet

α = angle between the direction of jet and direction of motion of the plate also called guide blade angle.

Θ = angle made by the relative velocity with the direction of motion at inlet also called vane angle at inlet.

V_{w1} and V_{f1} = the components of the velocity of jet V_1 in the direction of motion and perpendicular to the direction of motion of the vane respectively.

V_{w1} = it is also called as whirl velocity at inlet

V_{f1} = it is also known as velocity of flow at inlet

V_2 = velocity of jet, leaving the vane or velocity of jet at the outlet of the vane

u_2 = velocity of vane at outlet

B = angle made by the velocity V_2 with the direction of motion of the vane at outlet.

Φ = angle made by the relative velocity V_{r2} with the direction of motion of vane at outlet and also called vane angle at outlet.

V_{w2} and V_{f2} = the components of the velocity of jet V_2 in the direction of motion and perpendicular to the direction of motion of the vane at outlet respectively.

V_{w2} = it is also called as whirl velocity at outlet

V_{f2} = it is also known as velocity of flow at outlet

The triangles ABD and BCD Are the velocity triangles at inlet and outlet

If the vane is smooth and is having velocity in the direction of motion at inlet and outlet equal then we have $u_1 = u_2 = u$ = velocity of vane in the direction of motion and $V_{r1} = V_{r2}$

Now mass of water striking vane per second = $\rho a v_{r1}$ ……..(i)

Where a= area of the jet of water, v_{r1} = relative velocity at inlet

Force exerted by the jet in the direction of motion

F_x = mass of water striking per second x [initial velocity with which jet strikes in the direction of motion – final velocity of the jet in the direction of jet] ……(ii)

But, initial velocity with which jet strikes the vane = v_{r1}

The componet of this velocity in the direction of motion = $v_{r1} \cos\theta = (V_{w1} - u_1)$

Similarly,

the component of the relative velocity at outlet in the direction of motion = $- v_{r1} \cos\phi$

$= - (u_2 + V_{w2})$

$F_x = \rho a\, v_{r1}[(V_{w1} - u_1) - \{-(u_2 + V_{w2})\}]$

$= \rho a\, v_{r1}[V_{w1} - u_1 + u_2 - V_{w2}]$

$= \rho a\, v_{r1}[V_{w1} + V_{w2}]$ $(\because u_1 = u_2)$ ……(iii)

The equation (iii) is true only when angle B is an acute angle. If B = 90˚, the $V_{w2} = 0$, then equation (iii) becomes as,

$$F_x = \rho a\, v_{r1}[V_{w1}]$$

If B is an obtuse angle, the expression for F_x will become

$$F_x = \rho a\, v_{r1}[V_{w1} - V_{w2}]$$

Thus, in general, $F_x = \rho a\, v_{r1}[V_{w1} \pm V_{w2}]$

BEST, Asurali, Bhadrak

Work done per second on the vane by the jet = force x distance per second in the direction of force

$$= F_x \times u = \rho a\, v_{r1}[V_{w1} \pm V_{w2}] \times u$$

Work done per second per unit weight of fluid striking per second

$$= \frac{\rho a\, vr1[Vw1 \pm Vw2] \times u}{weight\ of\ fluid\ striking/_s} \frac{Nm/_s}{N/_s} = \frac{\rho a\, vr1[Vw1 \pm Vw2] \times u}{g\ X\ \rho a\, vr1}\ N\ m/_N$$

$$= \frac{1}{g}[V_{w1} \pm V_{w2}] \times u \quad N\ m/_N$$

Work done /sec per unit mass of fluid striking per second= $\frac{\rho a\, vr1[Vw1 \pm Vw2] \times u}{mass\ of\ fluid\ striking/_s} \frac{Nm/_s}{kg/_s}$

$$= \frac{\rho a\, vr1[Vw1 \pm Vw2] \times u}{\rho a\, vr1} \frac{Nm/_s}{kg/_s}$$

$$= [V_{w1} \pm V_{w2}] \times u \quad Nm/kg \qquad (iv)$$

Efficiency of jet – the work done by the jet on the vane given by (Iv) is the output of the jet where as the initial kinetic energy of the jet is the input. Hence the efficiency (Ƞ) of the jet is expressed as

$$\eta = \frac{\text{output}}{\text{input}} = \frac{\text{work done per second on the vane}}{\text{initial K.E per second of the jet}} \quad \frac{\rho a\, vr1[Vw1 \pm Vw2] \times u}{\frac{1}{2}mV1^2}$$

Where m = mass of the fluid per second in the jet = $\rho a\, v_1$

v_1 = initial velocity of jet

$$\because \eta = \frac{\rho a\, vr1[Vw1 \pm Vw2] \times u}{\frac{1}{2}(\rho a\, v1)V1^2}$$

Force On the Curved Plate When the Plate Is Moving in The Direction of Jet

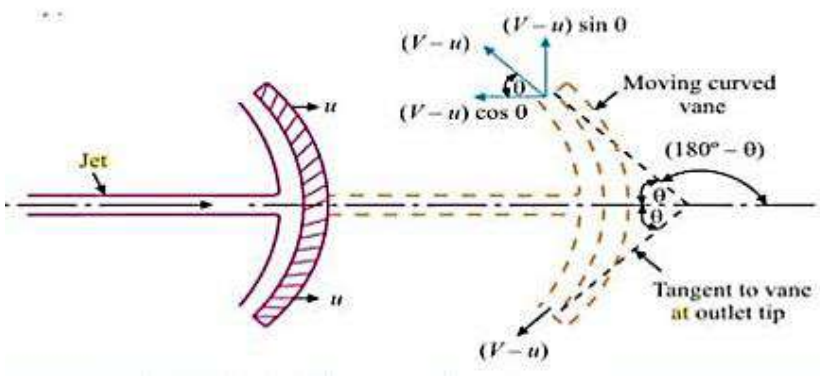

Let a jet of water strikes a curved plate at the centre of the plate which is moving with a uniform velocity in the direction of jet as shown in fig.

Let V = absolute velocity of jet

a = area of jet

u = velocity of the plate in the direction of jet

BEST, Asurali, Bhadrak

Relative velocity of the jet of water or the velocity with which jet strikes the curved plate = (V-u)

If the plate is smooth and friction less then the velocity with which the jet will be leaving the curved vane = (V-u)

This velocity can be resolved into two components, one in the direction of the jet and other perpendicular to the direction of jet.

Component of the velocity in the direction of jet = -(V-u) cos θ

(-ve sign is taking as at the outlet, the component is in the opposite direction of the jet)

Component of the velocity in the direction perpendicular to the direction of the jet

$$= (V-u) \sin \theta$$

Mass of water striking the plate = ρ x a x (V-u)

∴ Force exerted by the jet of water on the curved plate in the direction of jet,

F_x = mass striking x [initial velocity with which jet strikes the plate in the direction of jet – final velocity]

$= \rho a(V-u) [(V-u) – (-(V-u) \cos \theta)]$

$= \rho a(V-u) [(V-u) +(V-u) \cos \theta)]$

$= \rho a(V-u)^2[1+\cos\theta]$

Work done by the jet on the plate per second

= F_x x distance travelled per second in the direction of x

$= F_x \times u = \rho a(V-u)^2[1+\cos\theta] \times u$

$= \rho a(V-u)^2 \times u [1+\cos\theta]$

<u>Problem No. - 02</u>

A jet of water of diameter 7.5 m strikes a curved plate at its centre with a velocity of 20 m/s. the curved plate is moving with a velocity of 8 m/s in the direction of the jet. The jet is deflected through an angle of 165˚. Assuming the plate smooth find:

(1) Force through on the plate in the direction of jet,

BEST, Asurali, Bhadrak

(2) Power of the jet, and
(3) Efficiency of the jet

<u>solution</u>

Given data

Diameter of the jet, d = 7.5 cm = 0.075 m

Area, a = $A = \pi r^2$ = 0.004417 m^2

Velocity of jet, v = 20 m/s

Velocity of plate, u = 8 m/s

Angle of deflection of the jet, = 165˚

Angle made by the relative velocity at the outlet of the plate, θ = 15˚

1) Force exerted by the jet on the plate in the direction of jet,
   $F_x = \rho\ a\ (V-u)^2 \times [1+ \cos\theta]$
   = 1000 x 0.004417 x $(20-8)^2$ [1+ cos 15]
   = 1250.38 N (Ans)

Work done by the jet in the direction of jet= F_x x u

= 1250.38 x 8 = 10003.38 N m/s

Power of the jet = 10003.38/1000 = 10 kw (Ans)

Efficiency of the jet = output/input

= work done by the jet per second/ kinetic energy of jet per second

= 56.4% (Ans)

Problem no. – 03

A jet of water having a velocity of 20 m/s strikes a curved vane, which is moving with a velocity of 10 m/s. the jet makes an angle of 20˚ with the direction of motion of vane at inlet and leaves at an angle of 130˚ to the direction of motion of vane an outlet. Calculate

1. *Vane angles, so that the water enters and leaves the vane without any shock.*
2. *Work done per second per unit weight of water striking the vane per second.*

solution

velocity of jet, V_1 = 20 m/s

velocity of vane u_1 = 10 m/s

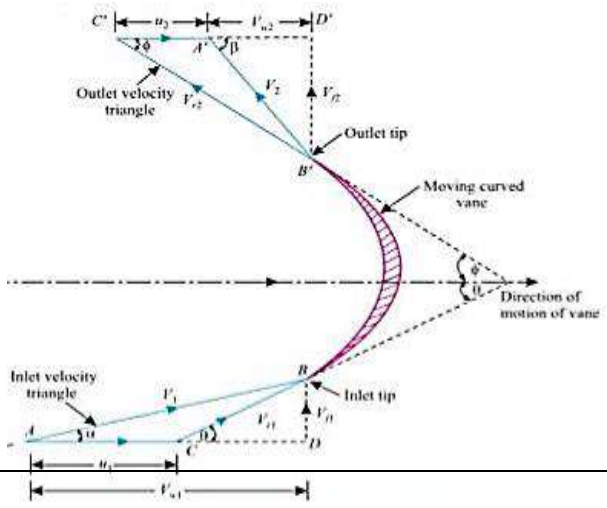

angle made by the jet at inlet, with direction of motion of vane, α = 20˚

Dr. Asurali, Bhadrak

angle made by the leaving jet, with the direction of motion = 130˚

β = 180˚ - 130˚ = 50˚

in this problem, $u_1 = u_2 = 10$ m/s

(1) Vane angle means angle made by the relative velocity at inlet and outlet, i.e., θ and ϕ

From the fig. ΔABD, we have $\tan\theta = \frac{BD}{CD}$

$$= \frac{Vf1}{AD-AC} = \frac{Vf1}{Vw1-u1} \ldots\ldots..(i)$$

Where, $Vf1 = V_1 \sin 20^\circ = 6.84$ m/s

$V_{w1} = V_1 \cos\alpha = 20 \times \cos 20 = 18.794$ m/s

$u_1 = 10$ m/s

$\tan\theta \frac{6.84}{18.794-10} = 0.778 \; or \; \theta = 37.875^\circ$

from Δ ABC, $\sin\theta = \frac{Vf1}{Vr1} = 11.14$ m/s

from, ΔEFG, applying sine rule, we have

$$\frac{Vr1}{\sin(180^\circ - \beta)} = \frac{Vr1}{\sin(\beta - \phi)} = \frac{11.14}{\sin 50} = \frac{10}{\sin(50^\circ - \phi)}$$

$\sin(50^\circ - \phi) = \frac{10 \; X \sin 50}{11.14} = 0.6876 = \sin 43.44^\circ$

$50^\circ - \phi = 43.44^\circ$ or $\phi = 6.56^\circ$

(ii) work done per second per unit weight of the water striking the vane per second is given by

$$= \frac{1}{g}[V_{w1} \pm V_{w2}] \times u \quad N\,m/N$$

$$= \frac{1}{9.81}[18.794 + 1.067] \times 10 \text{ Nm/N} = 20.24 \text{ Nm/N (Ans)}$$

Possible Short Type Questions with Answer

1. What do you mean by impact of jet?

Ans -The liquid comes out in the form of a jet from the outlet of the nozzle fitted in the outlet of the pipe through which the liquid is flowing under pressure. if some plate, which may be fixed or moving is placed in the path of the jet, a force is exerted by the jet on the plate. This force exerted by the jet on the plate is called impact of jet.

Possible long Type Questions

1.Derive an expression of force exerted by a jet on stationary curved plate? 2018(s)

2.A jet of water of diameter 7.5cm strikes a velocity of 20m/s. The curved plate is moving with a velocity of 8m/s in the direction of jet. The jet is deflected through an angle of 165˚. Assuming the plate is smooth and find-

(I)force exerted on planet in the direction of jet.

(ii) power of jet

BEST, Asurali, Bhadrak

(iii) efficiency of jet 2018(s)

3.Water is flowing through a pipe at the end of which a nozzle is fitted. The diameter of nozzle is 120mm and head of water at the centre of nozzle is 90m.find the force exerted by the jet of water on a fixed vertical plate. Take a coefficient of velocity is given as 0.95? 2019(s)

BEST, Asurali, Bhadrak